SSC
Steno

Previous Year Paper
13 Oct, 2023 Shift 2

Test Prime

ALL EXAMS, ONE SUBSCRIPTION

70,000+ Mock Tests

Personalised Report Card

Unlimited Re-Attempt

600+ Exam Covered

Previous Year Papers

500% Refund

IBPS

NABARD

INDIAN RAILWAYS

ATTEMPT FREE MOCK NOW

Exam Date	13/10/2023
Exam Time	12:30 PM - 2:30 PM
Subject	Stenographer Grade C and D Examination 2023

Section : **General Intelligence and Reasoning**

Q.1 निम्नलिखित में से उस समुच्चय का चयन कीजिए, जिसमें संख्याएँ उसी प्रकार से संबंधित हैं, जिस प्रकार दिए गए समुच्चय की संख्याएँ संबंधित हैं।
(नोट: संख्याओं को उसके घटक अंकों में विभाजित किए बिना, पूर्ण संख्याओं पर ही गणितीय संक्रियाएँ की जानी चाहिए। जैसे 13 - मान लीजिए 13 पर गणितीय संक्रियाएँ जैसे कि 13 में जोड़ना/घटाना/गुणा करना आदि किया जा सकता है। 13 को 1 और 3 में तोड़कर और फिर 1 और 3 पर गणितीय संक्रियाएँ करने की अनुमति नहीं है।)
(16, 400, 4)
(10, 256, 6)

Ans
✔ 1. (12, 441, 9)
✘ 2. (13, 497, 4)
✘ 3. (15, 422, 9)
✘ 4. (11, 388, 6)

Question ID : **26433083122**
Option 1 ID : **264330326323**
Option 2 ID : **264330326322**
Option 3 ID : **264330326321**
Option 4 ID : **264330326324**
Status : **Answered**
Chosen Option : **1**

Q.2 यदि '+' का अर्थ '–', ' –' का अर्थ '÷', '÷' का अर्थ '+', और '×' का अर्थ – है, तो निम्नलिखित व्यंजक का मान ज्ञात करें।

33 + 14 – 2 × 17 ÷ 71 = ?

Ans
✘ 1. 90
✘ 2. 100
✔ 3. 80
✘ 4. 70

Question ID : **264330130353**
Option 1 ID : **264330510523**
Option 2 ID : **264330510524**
Option 3 ID : **264330510525**
Option 4 ID : **264330510526**
Status : **Answered**
Chosen Option : **3**

Adda247 GET IT ON Google Play

Q.3 उस विकल्प का चयन कीजिए जो नीचे दिए गए शब्दों के उस सही क्रम को दर्शाता है, जिस क्रम में वे अंग्रेजी शब्दकोश में आएंगे।

1. Legerity
2. Legitimate
3. Legislation
4. Legendary
5. Legalist
6. Legging

Ans
✔ 1. 5, 4, 1, 6, 3, 2
✘ 2. 5, 4, 1, 2, 6, 3
✘ 3. 5, 4, 6, 2, 1, 3
✘ 4. 5, 4, 6, 3, 1, 2

Question ID : **264330144931**
Option 1 ID : **264330567980**
Option 2 ID : **264330567981**
Option 3 ID : **264330567982**
Option 4 ID : **264330567979**
Status : **Answered**
Chosen Option : **1**

Adda247

Q.4

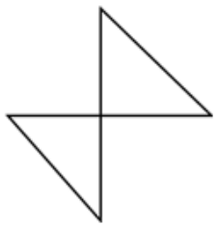

उस विकल्प का चयन करें जिसमें दी गई आकृति अंतर्निहित है (घुमाने की अनुमति नहीं है)।

Ans

✗ 1.

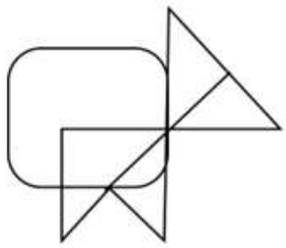

✗ 2.

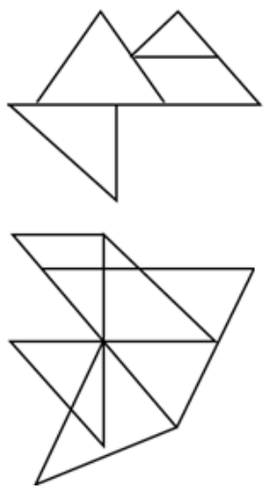

✓ 3.

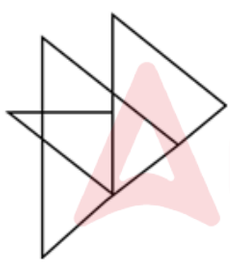

✗ 4.

Question ID : **264330132509**
Option 1 ID : **264330519134**
Option 2 ID : **264330519133**
Option 3 ID : **264330519131**
Option 4 ID : **264330519132**
Status : **Answered**
Chosen Option : **3**

Q.5 उस विकल्प का चयन कीजिए जो पाँचवीं संख्या से उसी प्रकार संबंधित हो, जैसे दूसरी संख्या पहली संख्या से संबंधित है और चौथी संख्या तीसरी संख्या से संबंधित है।
100 : 45 :: 200 : 70 : 300 : ?

Ans
1. 98
2. 200
3. 95
4. 105

Question ID : **26433089556**
Option 1 ID : **264330351726**
Option 2 ID : **264330351728**
Option 3 ID : **264330351725**
Option 4 ID : **264330351727**
Status : **Not Attempted and Marked For Review**
Chosen Option : **--**

Q.6 निम्नलिखित चार अक्षर-समूहों में से तीन एक निश्चित तरीके से आपस में संगत हैं, जबकि कोई एक उनसे असंगत है। असंगत अक्षर-समूह का चयन करें।

Ans
1. IRHQ
2. KPJO
3. FUET
4. DWEU

Question ID : **26433068783**
Option 1 ID : **264330269645**
Option 2 ID : **264330269647**
Option 3 ID : **264330269644**
Option 4 ID : **264330269646**
Status : **Answered**
Chosen Option : **4**

Adda247 GET IT ON Google Play

Q.7

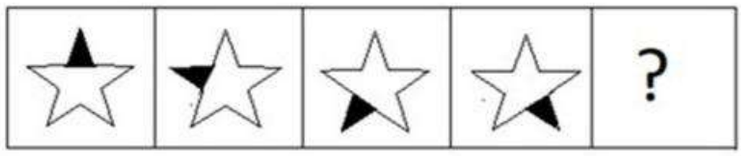

दिए गए विकल्पों में से उस आकृति का चयन करें, जो निम्नलिखित शृंखला में प्रश्नचिह्न (?) को प्रतिस्थापित करेगी।

Ans

✔ 1. 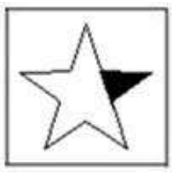

✘ 2. 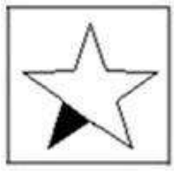

✘ 3. 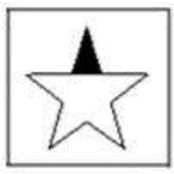

✘ 4. 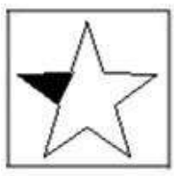

Question ID : **26433087158**
Option 1 ID : **264330342270**
Option 2 ID : **264330342271**
Option 3 ID : **264330342269**
Option 4 ID : **264330342272**
Status : **Answered**
Chosen Option : **1**

Adda247

Q.8

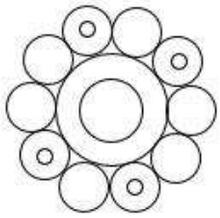

दी गई आकृति में कितने वृत्त हैं?

Ans
1. 15
2. 14
3. 17
4. 16 ✔

Question ID : **26433068627**
Option 1 ID : **264330269021**
Option 2 ID : **264330269023**
Option 3 ID : **264330269022**
Option 4 ID : **264330269020**
Status : **Answered**
Chosen Option : **4**

Q.9 दी गई श्रृंखला को पूरा करने के लिए कौन-सा अक्षर-समूह प्रश्न चिह्न (?) को प्रतिस्थापित करेगा?
RXBG, OVEK, ?, IRKS, FPNW

Ans
1. LUHO
2. LVHO
3. LTIO
4. LTHO ✔

Question ID : **26433067963**
Option 1 ID : **264330266365**
Option 2 ID : **264330266364**
Option 3 ID : **264330266366**
Option 4 ID : **264330266367**
Status : **Answered**
Chosen Option : **4**

Q.10 एक लड़की की ओर इशारा करते हुए अभिषेक ने कहा "वह मेरे दादा/नाना की इकलौती संतान की पुत्री है"। लड़की का अभिषेक से क्या संबंध है?

Ans
1. माँ
2. बुआ
3. पुत्री
4. बहन ✔

Question ID : **264330132337**
Option 1 ID : **264330518443**
Option 2 ID : **264330518446**
Option 3 ID : **264330518445**
Option 4 ID : **264330518444**
Status : **Answered**
Chosen Option : **4**

Q.11 उस समुच्चय का चयन कीजिए, जिसमें संख्याएँ उसी तरह से संबंधित हैं, जिस प्रकार दिए गए समुच्चय की संख्याएँ आपस में संबंधित हैं। (नोट: संख्याओं को उसके घटक अंकों में विभाजित किए बिना, पूर्ण संख्याओं पर ही गणितीय संक्रियाएँ की जानी चाहिए। जैसे 13 - मान लीजिए 13 पर गणितीय संक्रियाएँ जैसे कि 13 में जोड़ना/घटाना/गुणा करना आदि किया जा सकता है। 13 को 1 और 3 में तोड़कर और फिर 1 और 3 पर गणितीय संक्रियाएँ करने की अनुमति नहीं है।)
(11, 55, 29)
(8, 40, 20)

Ans
1. (12, 62, 32)
2. (7, 35, 25)
3. (6, 30, 14)
4. (9, 54, 23)

Question ID : **26433078965**
Option 1 ID : **264330309875**
Option 2 ID : **264330309872**
Option 3 ID : **264330309873**
Option 4 ID : **264330309874**
Status : **Answered**
Chosen Option : **3**

Q.12 'A + B' का अर्थ है 'A, B का बेटा है'
'A – B' का अर्थ है 'A, B की माँ है'
'A × B' का अर्थ है 'A, B का पिता है'
'A ÷ B' का अर्थ है 'A, B का भाई है'
यदि 'F × G ÷ K – M + S × W' है, तो निम्नलिखित में से कौन-सा कथन सही नहीं है?

Ans
1. S, K का पति है।
2. S, G का भाई है।
3. M, G का भांजा है।
4. G, S का साला है।

Question ID : **264330102487**
Option 1 ID : **264330402379**
Option 2 ID : **264330402377**
Option 3 ID : **264330402378**
Option 4 ID : **264330402380**
Status : **Answered**
Chosen Option : **2**

Q.13 नीचे तीन कथन और उसके बाद I, II और III संख्यांकित वाले तीन निष्कर्ष दिये गए हैं। यह मानते हुए कि कथनों म दी गई जानकारी सत्य है, भले ही ये कथन सामान्य रूप से ज्ञात तथ्यों से भिन्न प्रतीत होते हों, यह निर्णय कीजिए कि कौन सा/से निष्कर्ष इन कथनों का तार्किक रूप से अनुसरण करता है/करते हैं।

कथन:

सभी स्विच पंखे हैं।

कोई हीटर पंखा नहीं है।

कुछ तार हीटर हैं।

निष्कर्ष:

I. कुछ तार पंखे हैं।

II. कोई स्विच हीटर नहीं है।

III. कोई तार स्विच नहीं है।

Ans
1. निष्कर्ष I और II दोनों अनुसरण करते हैं।
2. केवल निष्कर्ष I अनुसरण करता है।
3. केवल निष्कर्ष II अनुसरण करता है।
4. निष्कर्ष I और III दोनों अनुसरण करते हैं।

Question ID : **264330144911**
Option 1 ID : **264330567899**
Option 2 ID : **264330567902**
Option 3 ID : **264330567901**
Option 4 ID : **264330567900**
Status : **Answered**
Chosen Option : **3**

Q.14

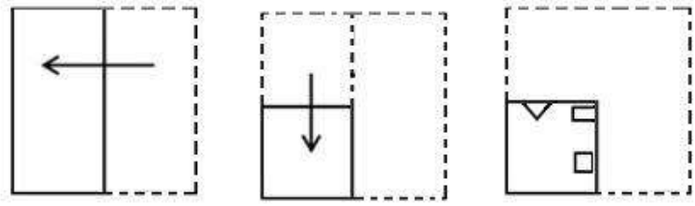

एक कागज को नीचे दर्शाए गए अनुसार मोड़ा और काटा जाता है। खोलने के बाद यह कैसा दिखाई देगा?

Ans

✔ 1. 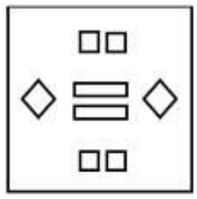

✘ 2. 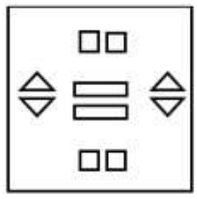

✘ 3. 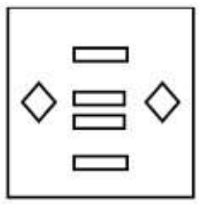

✘ 4. 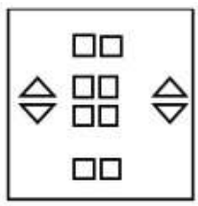

Question ID : **264330106337**
Option 1 ID : **264330417651**
Option 2 ID : **264330417652**
Option 3 ID : **264330417649**
Option 4 ID : **264330417650**
Status : **Answered**
Chosen Option : **1**

Q.15 निम्नलिखित में से कौन-सी संख्या दी गई श्रृंखला में प्रश्न चिह्न (?) को प्रतिस्थापित करेगी?
420, 342, 342, ?, 272

Ans
✘ 1. 324
✘ 2. 292
✔ 3. 272
✘ 4. 284

Question ID : **26433082433**
Option 1 ID : **264330323567**
Option 2 ID : **264330323566**
Option 3 ID : **264330323565**
Option 4 ID : **264330323568**
Status : **Answered**
Chosen Option : **3**

Adda247 GET IT ON Google Play

Q.16 उस विकल्प का चयन करें, जो छठी संख्या से उसी प्रकार संबंधित है, जिस प्रकार पहली संख्या दूसरी संख्या से और तीसरी संख्या चौथी संख्या से संबंधित है।
48 : 2 :: 448 : 6 :: ? : 8

Ans
1. 881
2. 512
3. 729
4. 900

Question ID : **26433087205**
Option 1 ID : **264330342459**
Option 2 ID : **264330342457**
Option 3 ID : **264330342458**
Option 4 ID : **264330342460**
Status : **Not Attempted and Marked For Review**
Chosen Option : **--**

Q.17 बिंदु A, बिंदु B से 35 m पूर्व में है। बिंदु C, बिंदु B से 28 m दक्षिण में है। बिंदु C, बिंदु D से 15 m पूर्व में है। बिंदु E, बिंदु D से 14 m उत्तर में है। बिंदु F, बिंदु E से 20 m पूर्व में है। बिंदु F के सापेक्ष बिंदु A किस दिशा में है?

Ans
1. उत्तर
2. पश्चिम
3. दक्षिण-पूव
4. उत्तर-पूर्व

Question ID : **264330131627**
Option 1 ID : **264330515608**
Option 2 ID : **264330515609**
Option 3 ID : **264330515607**
Option 4 ID : **264330515610**
Status : **Answered**
Chosen Option : **4**

Q.18 निम्नलिखित चार अक्षर-समूहों में से तीन एक निश्चित तरीके से आपस में संगत है, जबकि कोई एक उनसे असंगत है। असंगत अक्षर-समूह का चयन करें।

Ans
1. CXEW
2. FUHS
3. GTIR
4. MNOL

Question ID : **26433057232**
Option 1 ID : **264330223915**
Option 2 ID : **264330223913**
Option 3 ID : **264330223912**
Option 4 ID : **264330223914**
Status : **Answered**
Chosen Option : **1**

Adda247 GET IT ON Google Play

Q.19 यदि 'A' का अर्थ '÷' है, 'B' का अर्थ '×' है, 'C' का अर्थ '+' है और 'D' का अर्थ '−' है, तो निम्नलिखित समीकरण में प्रश्न चिह्न (?) के स्थान पर क्या आएगा?
3 B 29 D 1 C 9 A 9 = ?

Ans
1. 89
2. 69
3. 87
4. 88

Question ID : **264330141899**
Option 1 ID : **264330555916**
Option 2 ID : **264330555917**
Option 3 ID : **264330555918**
Option 4 ID : **264330555915**
Status : **Answered**
Chosen Option : **3**

Q.20 दो कथनों के बाद दो निष्कर्ष I और II दिए गए हैं। कथनों को सत्य मानते हुए, भले ही वे सामान्य रूप से ज्ञात तथ्यों से भिन्न प्रतीत होते हों, निर्णय लीजिए कि कौन सा/से निष्कर्ष कथनों का तार्किक रूप से अनुसरण करता/करते है/हैं।

कथन:

सभी चाबियाँ, ताले हैं।

सभी ताले, हैंडल हैं।

निष्कर्ष:

I. कुछ ताले, चाबियाँ हैं।

II. कुछ हैंडल, चाबियाँ हैं।

Ans
1. न तो निष्कर्ष I अनुसरण करता है और न ही II अनुसरण करता है
2. केवल निष्कर्ष II अनुसरण करता है
3. निष्कर्ष I और II दोनों अनुसरण करते ह
4. केवल निष्कर्ष I अनुसरण करता है

Question ID : **264330144956**
Option 1 ID : **264330568082**
Option 2 ID : **264330568080**
Option 3 ID : **264330568081**
Option 4 ID : **264330568079**
Status : **Answered**
Chosen Option : **3**

Q.21 उस विकल्प का चयन कीजिए जो चौथी संख्या से उसी प्रकार संबंधित है जिस प्रकार पहली संख्या दूसरी संख्या से संबंधित है और पांचवीं संख्या छठी संख्या से संबंधित है?

648 : 8 :: ? : 12 :: 18 : 2

Ans
1. 2028
2. 1840
3. 2648
4. 3240

Question ID : **264330144881**
Option 1 ID : **264330567782**
Option 2 ID : **264330567779**
Option 3 ID : **264330567780**
Option 4 ID : **264330567781**
Status : **Answered**
Chosen Option : **4**

Q.22 एक निश्चित कूट भाषा में, 'MARS' को '1752223' के रूप में लिखा जाता है और 'TIDE' को '241389' के रूप में लिखा जाता है। उसी भाषा में 'BABY' को कैसे लिखा जाएगा?

Ans
✔ 1. 65629
✘ 2. 65216
✘ 3. 86425
✘ 4. 79523

Question ID : **26433082564**
Option 1 ID : **264330324090**
Option 2 ID : **264330324091**
Option 3 ID : **264330324092**
Option 4 ID : **264330324089**
Status : **Answered**
Chosen Option : **1**

Q.23

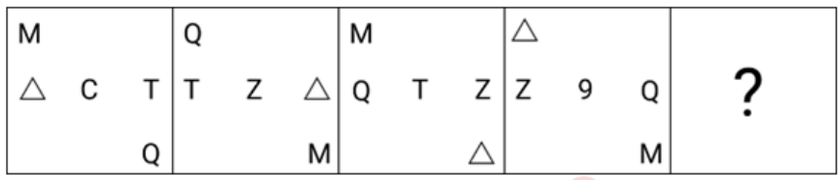

निम्नांकित श्रृंखला में पैटर्न को जारी रखने के लिए प्रश्नचिह्न (?) को किस आकृति द्वारा प्रतिस्थापित किया जाना चाहिए?

Ans

✔ 1.
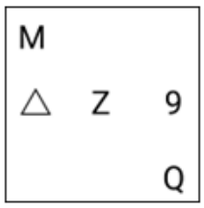

✘ 2.
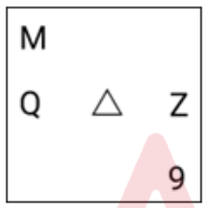

✘ 3.
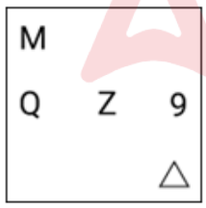

✘ 4.
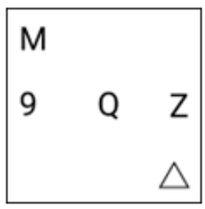

Question ID : **264330129592**
Option 1 ID : **264330507734**
Option 2 ID : **264330507735**
Option 3 ID : **264330507736**
Option 4 ID : **264330507737**
Status : **Answered**
Chosen Option : **3**

Adda247 GET IT ON Google Play

Q.24 एक निश्चित भाषा में यदि "SYSTEM" को "SYSMET" लिखा जाता है और "NEARER" को "AENRER" लिखा जाता है। उसी कूट भाषा में "FRACTION" को कैसे लिखा जाएगा?

Ans
1. ACRFTION
2. NOITCARF
3. CARFNOIT ✔
4. TOINCARF

Question ID : **26433081991**
Option 1 ID : **264330321797**
Option 2 ID : **264330321798**
Option 3 ID : **264330321799**
Option 4 ID : **264330321800**
Status : **Answered**
Chosen Option : **3**

Q.25 उस विकल्प का चयन करें जो तीसरे शब्द से उसी प्रकार संबंधित है जिस प्रकार दूसरा शब्द पहले शब्द से संबंधित है।
शब्दों को अर्थपूर्ण अंग्रेजी/हिन्दी शब्दों के रूप में माना जाना चाहिए और इन्हें शब्द में अक्षरों की संख्या/व्यंजनों की संख्या/स्वरों की संख्या के आधार पर एक-दूसरे से संबद्ध नहीं किया जाना चाहिए।)
त्रिभुज : 3 :: षट्भुज : ?

Ans
1. 8
2. 6 ✔
3. 5
4. 4

Question ID : **26433087288**
Option 1 ID : **264330342792**
Option 2 ID : **264330342791**
Option 3 ID : **264330342790**
Option 4 ID : **264330342789**
Status : **Answered**
Chosen Option : **2**

Q.26

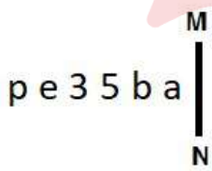

दर्पण को नीचे दर्शाए अनुसार MN पर रखे जाने पर दिए गए संयोजन की सही दर्पण छवि का चयन कीजिए।

Ans
1. 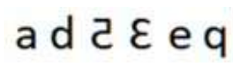
2. 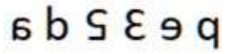
3. 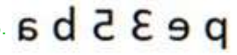 ✔
4. 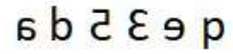

Question ID : **264330109213**
Option 1 ID : **264330429130**
Option 2 ID : **264330429129**
Option 3 ID : **264330429131**
Option 4 ID : **264330429132**
Status : **Answered**
Chosen Option : **3**

Q.27 आठ लड़कियां - L, M, N, O, P, Q, R और S - दो पंक्तियों में बैठी थीं, जिनमें से एक पंक्ति उत्तर की ओर अभिमुख है और दूसरी पंक्ति दक्षिण की ओर अभिमुख है। प्रत्येक पंक्ति में केवल चार कुर्सियाँ थीं। आसन्न लड़कियों के बीच समान दूरी है। एक पंक्ति में प्रत्येक व्यक्ति, दूसरी पंक्ति के किसी अन्य व्यक्ति के सामने है। Q और P एक-दूसरे के तिर्यक रूप से सामने हैं। M, P के सामने है। R, L के ठीक दाएं पड़ोस में है। S, M के दाएं दूसरे स्थान पर है। N, पंक्ति के किसी एक छोर पर है। O के सामने निम्नलिखित में से कौन सी लड़की बैठी है?

Ans
1. S
2. L
3. R
4. N

Question ID : **26433091577**
Option 1 ID : **264330359676**
Option 2 ID : **264330359673**
Option 3 ID : **264330359674**
Option 4 ID : **264330359675**
Status : **Answered**
Chosen Option : **3**

Q.28

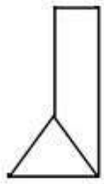

उस विकल्प का चयन करें जिसमें दी गई आकृति अंतर्निहित है (घुमाने की अनुमति नहीं है)।

Ans

✗ 1.

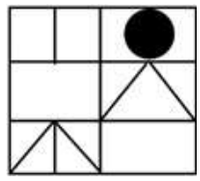

✓ 2.

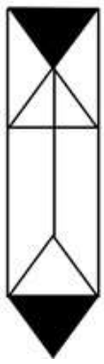

✗ 3.

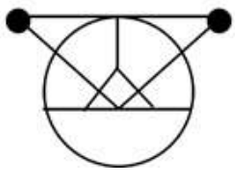

✗ 4.

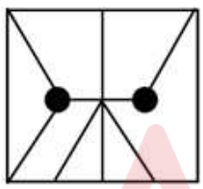

Question ID : **264330111655**
Option 1 ID : **264330438705**
Option 2 ID : **264330438706**
Option 3 ID : **264330438708**
Option 4 ID : **264330438707**
Status : **Answered**
Chosen Option : **2**

Q.29 कौन-सा अक्षर-समूह दी गई शृंखला की पूर्ति के लिए प्रश्नचिह्न (?) को प्रतिस्थापित करेगा?
BLRW, DMUX, FNXY, ?, JPDA

Ans
✓ 1. HOAZ
✗ 2. HAZO
✗ 3. HAYO
✗ 4. HOAX

Question ID : **26433076664**
Option 1 ID : **264330300722**
Option 2 ID : **264330300720**
Option 3 ID : **264330300721**
Option 4 ID : **264330300723**
Status : **Answered**
Chosen Option : **1**

Q.30 दिए गए विकल्पों में से उस संख्या का चयन कीजिए जो निम्नलिखित श्रृंखला में प्रश्न चिह्न (?) के स्थान पर आ सकती है।
64, 72, 81, 91, ?

Ans
1. 100
2. 102
3. 105
4. 104

Question ID : **264330112665**
Option 1 ID : **264330442745**
Option 2 ID : **264330442746**
Option 3 ID : **264330442748**
Option 4 ID : **264330442747**
Status : **Answered**
Chosen Option : **2**

Q.31 दिए गए समीकरण को संतुलित करने के लिए किन दो संख्याओं (अंकों को नहीं) को परस्पर बदलना होगा?

$(96 \div 12) + (7)^2 + 18 = 112 - (16 \times 3) - (69 \div 23)$

Ans
1. 7 और18
2. 18 और 16
3. 12 और 16
4. 7 और 3

Question ID : **264330144860**
Option 1 ID : **264330567696**
Option 2 ID : **264330567698**
Option 3 ID : **264330567697**
Option 4 ID : **264330567695**
Status : **Answered**
Chosen Option : **3**

Q.32 K, L, M, W, X, Y और Z ने एक परीक्षा में अलग-अलग अंक प्राप्त किए। K ने केवल दो व्यक्तियों से अधिक अंक प्राप्त किए। Y ने केवल L और W से कम अंक प्राप्त किए। M ने Z से अधिक, लेकिन X से कम अंक प्राप्त किए। W ने उच्चतम अंक प्राप्त नहीं किए। कितने लोगों ने X से कम अंक प्राप्त किए?

Ans
1. एक
2. कोई नहीं
3. तीन
4. तीन से अधिक

Question ID : **264330131660**
Option 1 ID : **264330515741**
Option 2 ID : **264330515740**
Option 3 ID : **264330515739**
Option 4 ID : **264330515742**
Status : **Answered**
Chosen Option : **3**

Q.33 निम्नलिखित में से कौन-सा पद दी गई श्रृंखला में प्रश्न-चिह्न (?) को प्रतिस्थापित करेगा?
UUW, WWY, YYA, AAC,?

Ans
✔ 1. CCE
✘ 2. AAF
✘ 3. LLM
✘ 4. CDJ

Question ID : **26433090154**
Option 1 ID : **264330354094**
Option 2 ID : **264330354096**
Option 3 ID : **264330354095**
Option 4 ID : **264330354093**
Status : **Answered**
Chosen Option : **1**

Q.34 निम्नांकित श्रृंखला में पैटर्न को जारी रखने के लिए प्रश्नचिह्न (?) को किस आकृति द्वारा प्रतिस्थापित किया जाना चाहिए?

M O L E 3 9	3 L O M 9 E	O 3 L 9 E M	E L 3 O M 9	?

Ans

✘ 1.
M	E	L	9
3			O

✘ 2.
9	E	3	O
M			L

✘ 3.
L	3	O	E
9			M

✔ 4.
3	E	L	M
9			O

Question ID : **264330129601**
Option 1 ID : **264330507773**
Option 2 ID : **264330507771**
Option 3 ID : **264330507770**
Option 4 ID : **264330507772**
Status : **Answered**
Chosen Option : **3**

Q.35 उस विकल्प का चयन करें जो पांचवीं संख्या से उसी प्रकार संबंधित है जैसे पहली संख्या दूसरी संख्या से और तीसरी संख्या चौथी संख्या से संबंधित है।
32 : 5 :: 76 : 13 :: 99 : ?

Ans
1. 13
2. 21
3. 11
4. 18

Question ID : **26433079109**
Option 1 ID : **264330310442**
Option 2 ID : **264330310443**
Option 3 ID : **264330310441**
Option 4 ID : **264330310440**
Status : **Answered**
Chosen Option : **4**

Q.36 निम्नलिखित में से कौन-सी संख्या, दी गई श्रृंखला में प्रश्नचिह्न (?) को प्रतिस्थापित करेगी?
52, 69, 86, 103, ?, 137

Ans
1. 123
2. 120
3. 109
4. 112

Question ID : **264330102153**
Option 1 ID : **264330401080**
Option 2 ID : **264330401079**
Option 3 ID : **264330401078**
Option 4 ID : **264330401077**
Status : **Answered**
Chosen Option : **2**

Q.37 सात लोग A, B, C, D, E, F और G उत्तर की तरफ मुंह करके एक सीधी पंक्ति में बैठे हुए हैं। D के बाएं केवल 1 व्यक्ति बैठा है। A, D के ठीक बगल में बैठा है। F और D के बीच में केवल 2 लोग बैठे हैं। C और G के बीच में केवल 3 लोग बैठे हैं। B, G का निकटतम पड़ोसी नहीं है। E और A के बीच में केवल 2 लोग बैठे हैं।

G के ठीक दाएं कौन बैठा है?

Ans
1. A
2. E
3. F
4. D

Question ID : **264330144962**
Option 1 ID : **264330568106**
Option 2 ID : **264330568105**
Option 3 ID : **264330568104**
Option 4 ID : **264330568103**
Status : **Answered**
Chosen Option : **2**

Q.38

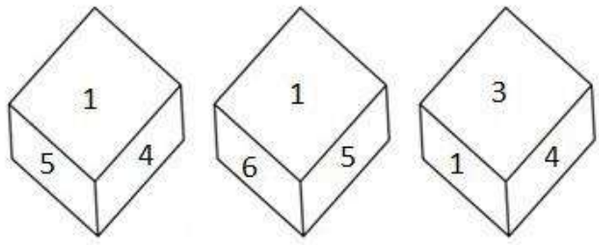

Figure 1 Figure 2 Figure 3

एक पासे के विभिन्न फलकों पर 1, 2, 3, 4, 5 और 6 लिखे गए हैं। उसी पासे की तीन अलग-अलग स्थितियाँ नीचे दर्शाई गई हैं। '1' दर्शाने वाले फलक के विपरीत फलक पर कौन-सी संख्या है?

Ans
✔ 1. 3
✘ 2. 6
✘ 3. 4
✘ 4. 2

Question ID : **26433080732**
Option 1 ID : **264330316862**
Option 2 ID : **264330316864**
Option 3 ID : **264330316863**
Option 4 ID : **264330316861**
Status : **Answered**
Chosen Option : **4**

Q.39 गणितीय चिह्नों के उस सही संयोजन का चयन करें जिसे 'A' के स्थान पर रखने पर दिया गया समीकरण संतुलित हो जाएगा।

52 A 12 A 15 A 3 A 6 A 5 A 15

Ans
✘ 1. +,–, ÷, ×, =, +
✘ 2.–, +, ÷, ×, =, +
✘ 3.–, +, ×, =, ÷, +
✔ 4.–, +, ÷, =, ×, +

Question ID : **264330144861**
Option 1 ID : **264330567701**
Option 2 ID : **264330567700**
Option 3 ID : **264330567699**
Option 4 ID : **264330567702**
Status : **Not Attempted and Marked For Review**
Chosen Option : **--**

Adda247 GET IT ON Google Play

Q.40 निम्नलिखित शब्दों को तार्किक और अर्थपूर्ण क्रम में दर्शाने वाले सही विकल्प का चयन करें।

1. पाक्षिक
2. त्रैमासिक
3. मासिक
4. द्वि-वार्षिक
5. वार्षिक

Ans
✗ 1. 1, 3, 5, 2, 4
✗ 2. 5, 3, 1, 2, 4
✗ 3. 5, 1, 3, 4, 2
✓ 4. 1, 3, 2, 4, 5

Question ID : **264330132911**
Option 1 ID : **264330520703**
Option 2 ID : **264330520706**
Option 3 ID : **264330520705**
Option 4 ID : **264330520704**
Status : **Answered**
Chosen Option : **4**

Q.41 इस प्रश्न में, एक कथन के बाद दो निष्कर्ष दिए गए हैं। दोनों में से कौन-सा/से निष्कर्ष सत्य है/हैं?

कथन: G = Y < U ≤ F > P > T < V

निष्कर्ष: I. F > G
II. F > T

Ans
✗ 1. केवल निष्कर्ष I सत्य है।
✗ 2. केवल निष्कर्ष II सत्य है।
✓ 3. निष्कर्ष I और II दोनों सत्य हैं।
✗ 4. न तो निष्कर्ष I और न ही II सत्य है।

Question ID : **26433057322**
Option 1 ID : **264330224272**
Option 2 ID : **264330224273**
Option 3 ID : **264330224274**
Option 4 ID : **264330224275**
Status : **Answered**
Chosen Option : **3**

Q.42 दिए गए समीकरण को संतुलित करने के लिए किन दो संख्याओं (अंकों को नहीं) को परस्पर बदलना होगा?
28 × 8 ÷ 2 + 13 + 30 = 50

Ans
✗ 1. 2, 30
✓ 2. 2, 8
✗ 3. 8, 28
✗ 4. 30, 50

Question ID : **264330129588**
Option 1 ID : **264330507721**
Option 2 ID : **264330507719**
Option 3 ID : **264330507718**
Option 4 ID : **264330507720**
Status : **Not Attempted and Marked For Review**
Chosen Option : **--**

Q.43 दिए गए विकल्पों में से उस संख्या का चयन कीजिए जो निम्नलिखित श्रृंखला में प्रश्न चिह्न (?) के स्थान पर आ सकती है।
47, 47, 48, 50, ?

Ans
1. 55
2. 51
3. 53
4. 52

Question ID : **264330112662**
Option 1 ID : **264330442736**
Option 2 ID : **264330442733**
Option 3 ID : **264330442735**
Option 4 ID : **264330442734**
Status : **Answered**
Chosen Option : **3**

Q.44 दिए गए विकल्पों में से उस संख्या का चयन कीजिए जो निम्नलिखित श्रृंखला में प्रश्न चिह्न (?) के स्थान पर आ सकती है।
73, 70, 64, 55, ?

Ans
1. 46
2. 45
3. 43
4. 42

Question ID : **264330112673**
Option 1 ID : **264330442779**
Option 2 ID : **264330442777**
Option 3 ID : **264330442780**
Option 4 ID : **264330442778**
Status : **Answered**
Chosen Option : **3**

Q.45 किसी हॉल की लंबाई और चौड़ाई क्रमशः 16 m और 13 m है। एक कुत्ता हड्डी पकड़ने के लिए एक बार चारों दीवारों के अनुदिश दौड़ता है। कुत्ता कुल कितनी दूरी तय करता है?

Ans
1. 58 m
2. 32 m
3. 29 m
4. 42 m

Question ID : **264330132105**
Option 1 ID : **264330517518**
Option 2 ID : **264330517516**
Option 3 ID : **264330517517**
Option 4 ID : **264330517515**
Status : **Answered**
Chosen Option : **1**

Q.46 तीन कथनों के बाद I, II, III और IV से संख्यांकित चार निष्कर्ष दिए गए हैं। कथनों को सत्य मानते हुए, भले ही वे सामान्य रूप से ज्ञात तथ्यों से भिन्न प्रतीत होते हों, तय करें कि दिए गए निष्कर्षों में से कौन सा/से निष्कर्ष कथनों का तार्किक रूप से अनुसरण करता है/करते हैं।

कथन:
सभी लैपटॉप, डेस्कटॉप हैं।
सभी डेस्कटॉप, प्रिंटर हैं।
कुछ प्रिंटर, मॉनीटर हैं।
निष्कर्ष:
I. कुछ लैपटॉप, मॉनीटर हैं।
II. कुछ मॉनीटर, डेस्कटॉप हैं।
III. सभी लैपटॉप, प्रिंटर हैं।
IV. कुछ मॉनीटर, प्रिंटर हैं।

Ans
✗ 1. केवल निष्कर्ष I और II अनुसरण करते ह
✗ 2. केवल निष्कर्ष I और IV अनुसरण करते ह
✓ 3. केवल निष्कर्ष III और IV अनुसरण करते ह
✗ 4. केवल निष्कर्ष II और III अनुसरण करते ह

Question ID : **26433097232**
Option 1 ID : **264330381625**
Option 2 ID : **264330381628**
Option 3 ID : **264330381627**
Option 4 ID : **264330381626**
Status : **Answered**
Chosen Option : **3**

Q.47 तीन कथनों के बाद दो निष्कर्ष I और II दिए गए हैं। कथनों को सत्य मानते हुए, भले ही वे सामान्य रूप से ज्ञात तथ्यों से भिन्न प्रतीत होते हों, निर्णय लीजिए कि कौन-सा/से निष्कर्ष कथनों का तार्किक रूप से अनुसरण करता है/करते हैं।
कथन:
सभी H, G हैं।
सभी V, H हैं।
कुछ V, I हैं।
निष्कर्ष:
I. कम से कम कुछ G, I हैं।
II. सभी I के H होने की संभावना है।

Ans
✗ 1. केवल निष्कर्ष I अनुसरण करता है
✓ 2. निष्कर्ष I और II दोनों अनुसरण करते ह
✗ 3. या तो निष्कर्ष I अनुसरण करता है या II अनुसरण करता है
✗ 4. न तो निष्कर्ष I अनुसरण करता है और न ही II अनुसरण करता है

Question ID : **26433081303**
Option 1 ID : **264330319057**
Option 2 ID : **264330319060**
Option 3 ID : **264330319058**
Option 4 ID : **264330319059**
Status : **Answered**
Chosen Option : **1**

Q.48 उस शब्द-युग्म का चयन करें जो नीचे दिए गए शब्दों के युग्म में व्यक्त किए गए संबंध के समान संबंध का सबसे अच्छा निरूपण करता है।
(शब्दों को अर्थपूर्ण अंग्रेजी शब्दों के रूप में माना जाना चाहिए और शब्द में अक्षरों की संख्या/व्यंजन/स्वरों की संख्या के आधार पर एक दूसरे से संबंधित नहीं होना चाहिए)

माल : स्टॉक

Ans
1. संगीतकार : संगीत
2. सामग्री : उपभोक्ता
3. दंगाई : उग्र भीड़
4. लोग : अपार्टमेंट

Question ID : **264330144913**
Option 1 ID : **264330567909**
Option 2 ID : **264330567910**
Option 3 ID : **264330567908**
Option 4 ID : **264330567907**
Status : **Answered**
Chosen Option : **3**

Q.49 13 जनवरी 2021 से 23 अगस्त 2021 तक दिनों की संख्या की गणना करें (दोनों दिन शामिल करके)?

Ans
1. 225
2. 227
3. 223
4. 221

Question ID : **264330144944**
Option 1 ID : **264330568032**
Option 2 ID : **264330568031**
Option 3 ID : **264330568033**
Option 4 ID : **264330568034**
Status : **Not Answered**
Chosen Option : **--**

Q.50 दिए गए समीकरण को संतुलित करने के लिए किन दो संख्याओं (अंकों को नहीं) को परस्पर बदलना होगा?
13 × 4 ÷ 26 + 15 – 18 = 5

Ans
1. 18, 26
2. 15, 5
3. 15, 18
4. 13, 5

Question ID : **264330129585**
Option 1 ID : **264330507707**
Option 2 ID : **264330507709**
Option 3 ID : **264330507708**
Option 4 ID : **264330507706**
Status : **Not Answered**
Chosen Option : **--**

Section : **General Awareness**

Q.1 _____ ने _____ में दूसरे ओलंपिक खेलों की मेज़बानी की थी?

Ans
✔ 1. फ्रांस, 1900
✘ 2. यूएसए, 1900
✘ 3. जापान, 1900
✘ 4. इंग्लैंड, 1900

Question ID : **264330110360**
Option 1 ID : **264330433717**
Option 2 ID : **264330433718**
Option 3 ID : **264330433720**
Option 4 ID : **264330433719**
Status : **Answered**
Chosen Option : **3**

Q.2 मार्च 2023 तक प्राप्त जानकारी के अनुसार, केंद्रीय युवा कार्यक्रम और खेल मंत्री कौन हैं?

Ans
✔ 1. अनुराग ठाकुर
✘ 2. एस. जयशंकर
✘ 3. किरेन रिजिजू
✘ 4. स्मृति ईरानी

Question ID : **264330165215**
Option 1 ID : **264330647961**
Option 2 ID : **264330647959**
Option 3 ID : **264330647960**
Option 4 ID : **264330647962**
Status : **Answered**
Chosen Option : **1**

Q.3 'अब्बा: गॉड्स ग्रेटेस्ट गिफ्ट टू अस' किस महान संगीतकार के पुत्रों द्वारा लिखा गया था?

Ans
✘ 1. अली अकबर खान
✔ 2. अमजद अली खान
✘ 3. आमिर खान
✘ 4. बिस्मिल्लाह खान

Question ID : **26433064249**
Option 1 ID : **264330251588**
Option 2 ID : **264330251590**
Option 3 ID : **264330251591**
Option 4 ID : **264330251589**
Status : **Answered**
Chosen Option : **4**

Q.4 'द अनफॉरगेटेबल्स' किस ग़ज़ल गायक के अर्ध-शास्त्रीय संगीत का संग्रह था?

Ans
✘ 1. तलत महमूद
✘ 2. मल्लिका पुखराज
✘ 3. मेहदी हसन
✔ 4. जगजीत सिंह

Question ID : **26433064243**
Option 1 ID : **264330251565**
Option 2 ID : **264330251567**
Option 3 ID : **264330251566**
Option 4 ID : **264330251564**
Status : **Answered**
Chosen Option : **4**

Adda247 GET IT ON Google Play

Q.5 भारत की भौतिक विशेषताओं के संदर्भ में, 'कयाल' _____ हैं।

Ans
✔ 1. अप्रवाही जल
✘ 2. पहाड़ियाँ
✘ 3. पर्वतीय दर
✘ 4. घाटियाँ

Question ID : **264330166800**
Option 1 ID : **264330654235**
Option 2 ID : **264330654238**
Option 3 ID : **264330654237**
Option 4 ID : **264330654236**
Status : **Not Answered**
Chosen Option : **--**

Q.6 हड़प्पा नगरों के निम्नलिखित समूहों में से किस समूह में अग्निवेदियां पाई गई हैं?

Ans
✔ 1. कालीबंगा और लोथल
✘ 2. मोहनजोदड़ो और हड़प्पा
✘ 3. बनावली और चन्हुदड़ो
✘ 4. मोहनजोदड़ो और धोलावीरा

Question ID : **264330141809**
Option 1 ID : **264330555558**
Option 2 ID : **264330555557**
Option 3 ID : **264330555555**
Option 4 ID : **264330555556**
Status : **Answered**
Chosen Option : **3**

Q.7 भारत में 1960 से 1980 के दशक में 'परमिट लाइसेंस राज' का प्रमुख उद्देश्य क्या था?

Ans
✘ 1. सरकार द्वारा केवल विदेशी कंपनियों को भारत में माल/वस्तुएं बेचने की अनुमति देना
✘ 2. सरकार द्वारा राष्ट्रीयकृत बैंकों को निजी कंपनियों को ऋण देने की अनुमति देना
✘ 3. सरकार द्वारा सार्वजनिक क्षेत्र के उपक्रमों को वस्तुओं का उत्पादन करने की अनुमति देना
✔ 4. सरकार द्वारा निजी कंपनियों को वस्तुएं बनाने की अनुमति देना

Question ID : **264330111745**
Option 1 ID : **264330439067**
Option 2 ID : **264330439068**
Option 3 ID : **264330439066**
Option 4 ID : **264330439065**
Status : **Answered**
Chosen Option : **4**

Q.8 1927 में डॉ. बी. आर. आंबेडकर द्वारा निम्नलिखित में से कौन-सा सत्याग्रह शुरू किया गया था?

Ans
✔ 1. महाड़ सत्याग्रह
✘ 2. नासिक मंदिर सत्याग्रह
✘ 3. धरासन सत्याग्रह
✘ 4. मुलशी सत्याग्रह

Question ID : **264330111401**
Option 1 ID : **264330437692**
Option 2 ID : **264330437690**
Option 3 ID : **264330437691**
Option 4 ID : **264330437689**
Status : **Answered**
Chosen Option : **2**

Q.9 हॉर्नबिल महोत्सव के संबंध में निम्नलिखित में से कौन-से कथन सत्य हैं?
A. हॉर्नबिल महोत्सव उत्तर-पूर्वी राज्य नागालैंड में मनाया जाता है।
B. यह महोत्सव जनवरी के महीने में मनाया जाता है।
C. इस महोत्सव के नाम की व्युत्पत्ति इस राज्य की लोककथाओं में प्रमुखता से वर्णित हॉर्नबिल नामक एक पक्षी के नाम से हुई है।

Ans
✔ 1. A और C दोन
✘ 2. A, B और C
✘ 3. B और C दोन
✘ 4. A और B दोन

Question ID : **264330114559**
Option 1 ID : **264330450323**
Option 2 ID : **264330450321**
Option 3 ID : **264330450322**
Option 4 ID : **264330450324**
Status : **Answered**
Chosen Option : **2**

Q.10 इंडोनेशिया में जन्मे अमेरिकी कोशिकानुवंशिकी विज्ञानी जो हिन तजियो (Joe Hin Tjio) ने 1956 में घोषणा की कि मानव गुणसूत्रों की सही संख्या _____ है।

Ans
✘ 1. 40
✔ 2. 46
✘ 3. 35
✘ 4. 49

Question ID : **264330113468**
Option 1 ID : **264330445958**
Option 2 ID : **264330445959**
Option 3 ID : **264330445957**
Option 4 ID : **264330445960**
Status : **Answered**
Chosen Option : **2**

Q.11 रंगास्वामी कप किस खेल से संबंधित है?

Ans
✘ 1. बास्केटबाल
✔ 2. हॉकी
✘ 3. फुटबॉल
✘ 4. वालीबाल

Question ID : **264330110329**
Option 1 ID : **264330433596**
Option 2 ID : **264330433595**
Option 3 ID : **264330433594**
Option 4 ID : **264330433593**
Status : **Answered**
Chosen Option : **2**

Adda247 GET IT ON Google Play

Q.12 निम्नलिखित में से किसे खाद्य में एक रासायनिक खतरा माना जाता है?

Ans
✗ 1. पत्थर
✗ 2. रेत
✓ 3. कीटनाशक अवशेष
✗ 4. आभूषण

Question ID : **264330131705**
Option 1 ID : **264330515919**
Option 2 ID : **264330515922**
Option 3 ID : **264330515921**
Option 4 ID : **264330515920**
Status : **Answered**
Chosen Option : **3**

Q.13 ध्रुवों और भूमध्य रेखा के पास क्षोभमंडल की ऊँचाई क्रमशः कितनी है?

Ans
✗ 1. 16 km और 6 km
✗ 2. 4 km और 16 km
✓ 3. 8 km और 18 km
✗ 4. 18 km और 8 km

Question ID : **264330117619**
Option 1 ID : **264330462504**
Option 2 ID : **264330462503**
Option 3 ID : **264330462501**
Option 4 ID : **264330462502**
Status : **Answered**
Chosen Option : **2**

Q.14 हिंदू पौराणिक कथाओं के अनुसार गुड़ी पड़वा उत्सव में गुड़ी का क्या अर्थ है?

Ans
✗ 1. शक्ति का प्रतीक
✓ 2. विजय का प्रतीक
✗ 3. सद्भाव का प्रतीक
✗ 4. शांति का प्रतीक

Question ID : **26433072645**
Option 1 ID : **264330284842**
Option 2 ID : **264330284840**
Option 3 ID : **264330284841**
Option 4 ID : **264330284843**
Status : **Answered**
Chosen Option : **1**

Q.15 वर्ष 2011 की जनगणना के अनुसार भारत की साक्षरता दर क्या है?

Ans
✗ 1. 82.14%
✗ 2. 16.68%
✗ 3. 65.46%
✓ 4. 72.98%

Question ID : **264330166815**
Option 1 ID : **264330654295**
Option 2 ID : **264330654298**
Option 3 ID : **264330654297**
Option 4 ID : **264330654296**
Status : **Answered**
Chosen Option : **4**

Adda247 GET IT ON Google Play

Q.16 निम्नलिखित में से किसे लोक नृत्य के लिए पद्म श्री 2023 से सम्मानित किया गया है?

Ans
✔ 1. रानी मचैया
✘ 2. कृष्णा पटेल
✘ 3. शांति परमार
✘ 4. अजय कुमार मंडावी

Question ID : **264330157013**
Option 1 ID : **264330615428**
Option 2 ID : **264330615430**
Option 3 ID : **264330615429**
Option 4 ID : **264330615427**
Status : **Answered**
Chosen Option : **1**

Q.17 शतरंज का एकमात्र ऐसा मोहरा कौन-सा है, जो L आकार में किसी भी वर्ग में जा सकता है?

Ans
✔ 1. घोड़ा
✘ 2. वज़ीर
✘ 3. राजा
✘ 4. हाथी

Question ID : **264330119288**
Option 1 ID : **264330467441**
Option 2 ID : **264330467439**
Option 3 ID : **264330467442**
Option 4 ID : **264330467440**
Status : **Answered**
Chosen Option : **1**

Q.18 अनिंदिता नियोगी अनाम ने निम्नलिखित में से किस श्रेणी में राष्ट्रीय नृत्य शिरोमणि पुरस्कार प्राप्त किया?

Ans
✔ 1. कथक
✘ 2. मणिपुरी
✘ 3. भरतनाट्यम
✘ 4. कुचिपुड़ी

Question ID : **264330157014**
Option 1 ID : **264330615433**
Option 2 ID : **264330615434**
Option 3 ID : **264330615432**
Option 4 ID : **264330615431**
Status : **Answered**
Chosen Option : **2**

Q.19 निम्नलिखित में से किस स्थिति में, विशेषकर प्रारंभिक गर्भावस्था के दौरान, आयोडीन और थायराइड हार्मोन की कमी के कारण गंभीर शारीरिक और मानसिक मंदता हो जाती है?

Ans
✘ 1. प्राकगर्भाक्षेपक (Preeclampsia)
✘ 2. आविषद्रव्यता (Toxoplasmosis)
✔ 3. अवटुवामनता (Cretinism)
✘ 4. उपदंश (Syphilis)

Question ID : **264330113465**
Option 1 ID : **264330445947**
Option 2 ID : **264330445948**
Option 3 ID : **264330445946**
Option 4 ID : **264330445945**
Status : **Answered**
Chosen Option : **1**

Adda247 GET IT ON Google Play

Q.20 एनी बेसेंट की 'होम रूल लीग' भारत के निम्नलिखित में से किस स्थान पर केंद्रित थी?

Ans
✗ 1. बॉम्बे
✗ 2. बनारस
✗ 3. कलकत्ता
✓ 4. मद्रास

Question ID : **264330165395**
Option 1 ID : **264330648662**
Option 2 ID : **264330648660**
Option 3 ID : **264330648661**
Option 4 ID : **264330648659**
Status : **Answered**
Chosen Option : **4**

Q.21 निम्नलिखित में से किस अनुच्छेद के तहत 'समान न्याय और मुफ्त कानूनी सहायता' प्रदान करने का प्रावधान है?

Ans
✓ 1. अनुच्छेद 39 A
✗ 2. अनुच्छेद 48 A
✗ 3. अनुच्छेद 43 B
✗ 4. अनुच्छेद 43 A

Question ID : **264330112780**
Option 1 ID : **264330443205**
Option 2 ID : **264330443208**
Option 3 ID : **264330443207**
Option 4 ID : **264330443206**
Status : **Answered**
Chosen Option : **1**

Q.22 एशियाई खेलों की मेजबानी करने वाला पहला देश कौन-सा था?

Ans
✗ 1. जापान
✓ 2. भारत
✗ 3. चीन
✗ 4. श्रीलंका

Question ID : **264330110328**
Option 1 ID : **264330433591**
Option 2 ID : **264330433589**
Option 3 ID : **264330433590**
Option 4 ID : **264330433592**
Status : **Answered**
Chosen Option : **1**

Q.23 ऊर्जा संरक्षण (संशोधन) विधेयक, 2022 में निम्नलिखित में से क्या शामिल नहीं है?

Ans
✗ 1. नामित उपभोक्ताओं के लिए एक गैर-जीवाश्म-ईंधन जनादेश
✓ 2. ऊर्जा खपत मानकों के दायरे को कम करना
✗ 3. कार्बन क्रेडिट ट्रेडिंग योजना की स्थापना
✗ 4. ब्यूरो ऑफ एनर्जी एफिशिएंसी (BEE) गवर्निंग काउंसिल के विस्तार का निर्णय

Question ID : **264330158488**
Option 1 ID : **264330621311**
Option 2 ID : **264330621314**
Option 3 ID : **264330621312**
Option 4 ID : **264330621313**
Status : **Answered**
Chosen Option : **1**

Adda247 GET IT ON Google Play

Q.24 भारत की जनगणना (2011) के अनुसार, राज्यों के किस समूह में ग्रामीण जनसंख्या का प्रतिशत बहुत अधिक है?

Ans
✗ 1. गोवा और ओडिशा
✗ 2. राजस्थान और गुजरात
✗ 3. पंजाब और हरियाणा
✓ 4. बिहार और सिक्किम

Question ID : **264330119922**
Option 1 ID : **264330469966**
Option 2 ID : **264330469965**
Option 3 ID : **264330469964**
Option 4 ID : **264330469963**
Status : **Answered**
Chosen Option : **2**

Q.25 मुद्रा आपूर्ति की अवधारणा में, M4 _____ को संदर्भित करता है।

Ans
✗ 1. M1+ बैंकों में जनता की सावधि जमाराशियां
✗ 2. M1 + डाकघर बचत जमाराशियां
✗ 3. जनता के पास उपलब्ध मुद्रा
✓ 4. M3 + कुल डाकघर जमाराशियां

Question ID : **264330109977**
Option 1 ID : **264330432187**
Option 2 ID : **264330432185**
Option 3 ID : **264330432188**
Option 4 ID : **264330432186**
Status : **Answered**
Chosen Option : **1**

Q.26 संश्लिष्ट फाइबर, प्रत्यास्थलक, पॉलिमर और पृष्ठसक्रियक मध्यवर्ती सभी _____ उद्योगों के उपसमूह हैं।

Ans
✗ 1. टेक्सटाइल
✓ 2. पेट्रोकेमिकल
✗ 3. चीनी
✗ 4. औषध

Question ID : **264330163216**
Option 1 ID : **264330640176**
Option 2 ID : **264330640175**
Option 3 ID : **264330640177**
Option 4 ID : **264330640178**
Status : **Answered**
Chosen Option : **1**

Q.27 राज्य की विधान सभा के समक्ष प्रतिवर्ष वार्षिक वित्तीय विवरण कौन प्रस्तुत करवाएगा?

Ans
✗ 1. उपमुख्यमंत्री
✗ 2. मुख्यमंत्री
✗ 3. राष्ट्रपति
✓ 4. राज्यपाल

Question ID : **264330130790**
Option 1 ID : **264330512274**
Option 2 ID : **264330512271**
Option 3 ID : **264330512272**
Option 4 ID : **264330512273**
Status : **Answered**
Chosen Option : **4**

Adda247 GET IT ON Google Play

Q.28 भारत का सबसे बड़ा स्तूप निम्नलिखित में से कौन-सा है?

Ans
✗ 1. महा स्तूप
✓ 2. केसरिया स्तूप
✗ 3. सांची स्तूप
✗ 4. शांति स्तूप

Question ID : **26433066553**
Option 1 ID : **264330260736**
Option 2 ID : **264330260739**
Option 3 ID : **264330260738**
Option 4 ID : **264330260737**
Status : **Answered**
Chosen Option : **3**

Q.29 निम्नलिखित में से कौन-सा प्रोटोजोआ नहीं है?

Ans
✗ 1. अमीबा
✗ 2. यूग्लीना
✗ 3. प्लाज्मोडियम
✓ 4. स्काइफा

Question ID : **264330111879**
Option 1 ID : **264330439602**
Option 2 ID : **264330439603**
Option 3 ID : **264330439604**
Option 4 ID : **264330439601**
Status : **Answered**
Chosen Option : **3**

Q.30 सत्रीया के एकांकी नाटक को क्या कहते हैं?

Ans
✗ 1. एकम नाट
✓ 2. अंकिया नाट
✗ 3. विशेषम नाट
✗ 4. अनंत नाट

Question ID : **264330109274**
Option 1 ID : **264330429376**
Option 2 ID : **264330429374**
Option 3 ID : **264330429375**
Option 4 ID : **264330429373**
Status : **Not Answered**
Chosen Option : **--**

Q.31 'द माउंटेन ऑफ लाइट' उपन्यास की लेखिका कौन हैं?

Ans
✗ 1. ज़रीन खान
✗ 2. अनुकृति उपाध्याय
✗ 3. मीना कंदासामी
✓ 4. इंदु सुंदरेसन

Question ID : **26433071715**
Option 1 ID : **264330281287**
Option 2 ID : **264330281284**
Option 3 ID : **264330281285**
Option 4 ID : **264330281286**
Status : **Not Answered**
Chosen Option : **--**

Adda247 GET IT ON Google Play

Q.32 निम्नलिखित रसायनों से मेथिल क्लोराइड के रासायनिक सूत्र की पहचान कीजिए।

Ans
✔ 1. CH_3Cl
✘ 2. C_2H_6
✘ 3. CH_4
✘ 4. C_2H_2

Question ID : **264330137302**
Option 1 ID : **264330537837**
Option 2 ID : **264330537838**
Option 3 ID : **264330537835**
Option 4 ID : **264330537836**
Status : **Answered**
Chosen Option : **1**

Q.33 निम्नलिखित में से किस सुल्तान ने सामंतों की शक्ति को कमजोर करने के लिए विनियमनों की एक श्रृंखला तैयार की थी?

Ans
✘ 1. बलबन
✘ 2. इल्तुतमिश
✘ 3. मुहम्मद बिन तुगलक
✔ 4. अलाउद्दीन खिलजी

Question ID : **264330109007**
Option 1 ID : **264330428306**
Option 2 ID : **264330428305**
Option 3 ID : **264330428307**
Option 4 ID : **264330428308**
Status : **Answered**
Chosen Option : **4**

Q.34 'आई नो व्हाई द केज्ड बर्ड सिंग्स (I Know Why the Caged Bird Sings)' _____ की आत्मकथा है।

Ans
✘ 1. मिशेल ओबामा
✔ 2. माया एंजेलो
✘ 3. पेट्रीशिया लॉकवुड
✘ 4. डॉली अल्डरटन

Question ID : **264330144841**
Option 1 ID : **264330567619**
Option 2 ID : **264330567620**
Option 3 ID : **264330567621**
Option 4 ID : **264330567622**
Status : **Not Answered**
Chosen Option : **--**

Q.35 1803 में समीकरण $C = KP_{gas}$ किसके द्वारा प्रतिपादित किया गया था?

Ans
✘ 1. एडम मैरियट
✘ 2. रॉबर्ट बॉयल
✘ 3. जैक्स चाल्स
✔ 4. विलियम हेनरी

Question ID : **264330141687**
Option 1 ID : **264330555068**
Option 2 ID : **264330555069**
Option 3 ID : **264330555070**
Option 4 ID : **264330555067**
Status : **Not Answered**
Chosen Option : **--**

Q.36 भारत के अधिकांश शास्त्रीय नृत्य रूपों की उत्पत्ति _____ से हुई है।

Ans
1. यजुर्वेद
2. अथर्ववेद
3. अर्थशास्त्र
4. नाट्यशास्त्र

Question ID : **264330109273**
Option 1 ID : **264330429371**
Option 2 ID : **264330429369**
Option 3 ID : **264330429370**
Option 4 ID : **264330429372**
Status : **Answered**
Chosen Option : **4**

Q.37 1990-91 के दौरान, इस्पात के उत्पादन में सार्वजनिक क्षेत्र और निजी क्षेत्र की हिस्सेदारी क्रमशः _____ थी।

Ans
1. 40% और 60%
2. 55% और 45%
3. 49% और 51%
4. 46% और 54%

Question ID : **26433064529**
Option 1 ID : **264330252708**
Option 2 ID : **264330252711**
Option 3 ID : **264330252710**
Option 4 ID : **264330252709**
Status : **Answered**
Chosen Option : **1**

Q.38 निम्नलिखित में से किसने 641 ई. में चीनी दरबार में अपना दूत भेजा था?

Ans
1. नरसिंहवर्मन द्वितीय
2. नरसिंहवर्मन प्रथम
3. पुलकेशिन प्रथम
4. हर्षवर्धन

Question ID : **264330112144**
Option 1 ID : **264330440662**
Option 2 ID : **264330440663**
Option 3 ID : **264330440664**
Option 4 ID : **264330440661**
Status : **Not Answered**
Chosen Option : **--**

Adda247 GET IT ON Google Play

Q.39 क्लोरोफ्लोरोकार्बन (CFC) के बारे में निम्नलिखित में से कौन-सा दावा सही है?

Ans
- ✗ 1. CFC का उपयोग ओजोन परत के सुधारक के रूप में किया जाता है
- ✓ 2. CFC का उपयोग प्रशीतक के रूप में किया जाता है
- ✗ 3. CFC का उपयोग क्षोभमंडल के सुधारक के रूप में किया जाता है
- ✗ 4. CFC का उपयोग हवाई जहाजों के लिए ईंधन के रूप में किया जाता है

Question ID : **264330131721**
Option 1 ID : **264330515984**
Option 2 ID : **264330515986**
Option 3 ID : **264330515983**
Option 4 ID : **264330515985**
Status : **Answered**
Chosen Option : **2**

Q.40 भारतीय राष्ट्रीय कांग्रेस के पहले वार्षिक अधिवेशन के अध्यक्ष कौन थे?

Ans
- ✗ 1. दादाभाई नौरोजी (Dadabhai Naoroji)
- ✗ 2. ए.ओ. ह्यूम (AO Hume)
- ✗ 3. सुरेंद्र नाथ बनर्जी (Surendra Nath Banerjee)
- ✓ 4. डब्ल्यू.सी. बनर्जी (WC Banerjee)

Question ID : **264330112180**
Option 1 ID : **264330440806**
Option 2 ID : **264330440808**
Option 3 ID : **264330440805**
Option 4 ID : **264330440807**
Status : **Answered**
Chosen Option : **2**

Q.41 निम्नलिखित में से कौन-सा वेद कृष्ण और शुक्ल दो पाठ भेदों में उपलब्ध है, और उसमें सार्वजनिक या व्यक्तिगत रूप से की जाने वाली अनुष्ठानों विधियों का वर्णन है?

Ans
- ✗ 1. अथर्ववेद
- ✗ 2. सामवेद
- ✗ 3. ऋग्वेद
- ✓ 4. यजुर्वेद

Question ID : **264330165334**
Option 1 ID : **264330648415**
Option 2 ID : **264330648416**
Option 3 ID : **264330648417**
Option 4 ID : **264330648418**
Status : **Not Answered**
Chosen Option : **--**

Q.42 मुद्रा आपूर्ति के संदर्भ में सही कथनों की पहचान कीजिए।
(i) मुद्रा आपूर्ति, किसी विशेष समय में जनता द्वारा रखे गए धन की कुल मात्रा को संदर्भित करती है।
(ii) मुद्रा आपूर्ति एक प्रवाह अवधारणा है।
(iii) M1, मुद्रा आपूर्ति का सबसे तरल उपाय है।

Ans
✗ 1. केवल (ii) और (iii)
✗ 2. केवल (i)
✗ 3. केवल (ii)
✓ 4. केवल (i) और (iii)

Question ID : **264330109092**
Option 1 ID : **264330428648**
Option 2 ID : **264330428645**
Option 3 ID : **264330428647**
Option 4 ID : **264330428646**
Status : **Not Answered**
Chosen Option : **--**

Q.43 द्रोणाचार्य पुरस्कार किस वर्ष शुरू किया गया था?

Ans
✗ 1. 1990 में
✓ 2. 1985 में
✗ 3. 1980 में
✗ 4. 1961 में

Question ID : **264330110366**
Option 1 ID : **264330433742**
Option 2 ID : **264330433741**
Option 3 ID : **264330433744**
Option 4 ID : **264330433743**
Status : **Not Answered**
Chosen Option : **--**

Q.44 जनवरी 2023 तक प्राप्त जानकारी के अनुसार, हिमाचल प्रदेश के मुख्यमंत्री कौन हैं?

Ans
✓ 1. सुखविंदर सिंह सुक्खू
✗ 2. अशोक गहलोत
✗ 3. पुष्कर सिंह धामी
✗ 4. भूपेश बघेल

Question ID : **264330165223**
Option 1 ID : **264330647993**
Option 2 ID : **264330647994**
Option 3 ID : **264330647992**
Option 4 ID : **264330647991**
Status : **Answered**
Chosen Option : **1**

Adda247 GET IT ON Google Play

Q.45 2011 की जनगणना के अनुसार, कुल वैश्विक आबादी की कितने प्रतिशत जनसंख्या भारत में है?

Ans
✗ 1. 14.68%
✓ 2. 17.5%
✗ 3. 20.32%
✗ 4. 15.45%

Question ID : **264330119911**
Option 1 ID : **264330469920**
Option 2 ID : **264330469921**
Option 3 ID : **264330469919**
Option 4 ID : **264330469922**
Status : **Answered**
Chosen Option : **1**

Q.46 उस तत्व की पहचान कीजिए जिसका परमाणु क्रमांक 7 है।

Ans
✗ 1. ऑक्सीजन
✗ 2. कैल्शियम
✓ 3. नाइट्रोजन
✗ 4. क्लोरीन

Question ID : **264330134864**
Option 1 ID : **264330528392**
Option 2 ID : **264330528391**
Option 3 ID : **264330528394**
Option 4 ID : **264330528393**
Status : **Answered**
Chosen Option : **4**

Q.47 रावी, चिनाब और झेलम किस नदी की सहायक नदियां हैं?

Ans
✗ 1. तुंगभद्रा
✓ 2. सिंधु
✗ 3. कावेरी
✗ 4. कृष्णा

Question ID : **264330169996**
Option 1 ID : **264330666659**
Option 2 ID : **264330666661**
Option 3 ID : **264330666660**
Option 4 ID : **264330666662**
Status : **Answered**
Chosen Option : **2**

Q.48 संरचनात्मक भूविज्ञान किससे संबंधित है?

Ans
✗ 1. मृदा के घटकों और उसकी रासायनिक प्रकृति
✗ 2. ज्वालामुखी निर्माण के कारण
✓ 3. शैल संरचनाओं के विकास के रूप, वर्गीकरण, तंत्र और कारण
✗ 4. शैलों की आयु

Question ID : **264330111916**
Option 1 ID : **264330439751**
Option 2 ID : **264330439752**
Option 3 ID : **264330439750**
Option 4 ID : **264330439749**
Status : **Answered**
Chosen Option : **4**

Adda247 GET IT ON Google Play

Q.49 फरवरी 2023 में, नीति आयोग के नए मुख्य कार्यकारी अधिकारी के रूप में कार्यभार किसने ग्रहण किया?

Ans
✔ 1. बी.वी.आर. सुब्रह्मण्यम
✘ 2. टी.वी. सोमनाथन
✘ 3. अजय कुमार भल्ला
✘ 4. अमिताभ कांत

Question ID : **264330158507**
Option 1 ID : **264330621388**
Option 2 ID : **264330621389**
Option 3 ID : **264330621390**
Option 4 ID : **264330621387**
Status : **Answered**
Chosen Option : **1**

Q.50 भारत में हवाई परिवहन निम्नलिखित में से किस वर्ष में शुरू किया गया था?

Ans
✘ 1. 1932
✘ 2. 1948
✘ 3. 1954
✔ 4. 1911

Question ID : **264330163223**
Option 1 ID : **264330640204**
Option 2 ID : **264330640205**
Option 3 ID : **264330640206**
Option 4 ID : **264330640203**
Status : **Not Answered**
Chosen Option : **--**

Section : **English Language and Comprehension**

Q.1 **Select the option that expresses the following sentence in indirect speech.**

The teacher said, "The university will be closed tomorrow."

Ans
✔ 1. The teacher said that the university would be closed the day after.
✘ 2. The teacher asked that the university will be closed the day after.
✘ 3. The teacher said that the university will be closing tomorrow.
✘ 4. The teacher said that the university would be closed tomorrow.

Question ID : **264330163353**
Option 1 ID : **264330640705**
Option 2 ID : **264330640704**
Option 3 ID : **264330640706**
Option 4 ID : **264330640703**
Status : **Answered**
Chosen Option : **1**

Adda247 GET IT ON Google Play

Q.2 **Select the correct option to substitute the underlined segment in the given sentence. If no substitution is required, select 'No substitution'.**

Shreya prefers ice-cream <u>than</u> chocolates.

Ans
✔ 1. to
✘ 2. No substitution
✘ 3. over
✘ 4. from

Question ID : **26433090825**
Option 1 ID : **264330356722**
Option 2 ID : **264330356724**
Option 3 ID : **264330356721**
Option 4 ID : **264330356723**
Status : **Answered**
Chosen Option : **1**

Q.3 **Select the option that expresses the given sentence in reported speech.**
He said, "I have forgotten the combination of my safe".

Ans
✘ 1. He said that he had been forgotten the combination of his safe.
✘ 2. He said that he has forgotten the combination of his safe.
✘ 3. He said that he has been forgotten the combination of his safe.
✔ 4. He said that he had forgotten the combination of his safe.

Question ID : **264330137435**
Option 1 ID : **264330538370**
Option 2 ID : **264330538367**
Option 3 ID : **264330538369**
Option 4 ID : **264330538368**
Status : **Answered**
Chosen Option : **4**

Q.4 **In the following questions a statement has been given with highlighted text. Select the options that can replace the text with correct idiom or phrase.**
He is too afraid of heights after the bungee jumping experience.

Ans
✘ 1. Pour out one's heart
✘ 2. Break the bank
✔ 3. Once bitten twice shy
✘ 4. Light at the end of tunnel

Question ID : **264330120758**
Option 1 ID : **264330473250**
Option 2 ID : **264330473247**
Option 3 ID : **264330473248**
Option 4 ID : **264330473249**
Status : **Marked For Review**
Chosen Option : **1**

Adda247

Adda247 GET IT ON Google Play

Q.5 **Select the most appropriate ANTONYM of the underlined word.**
When William gets angry, he starts to act like an <u>imbecile</u>.

Ans
✗ 1. Pleasing
✗ 2. Cheerful
✓ 3. Intelligent
✗ 4. Fierce

Question ID : **264330140492**
Option 1 ID : **264330550347**
Option 2 ID : **264330550350**
Option 3 ID : **264330550349**
Option 4 ID : **264330550348**
Status : **Answered**
Chosen Option : **3**

Q.6 **Parts of the following sentence have been given as options. Select the option that contains an error.**
He is enjoying the programme very much. He want to stay till the end.

Ans
✗ 1. He is enjoying
✗ 2. stay till the end
✓ 3. He want to
✗ 4. the program very much

Question ID : **264330100236**
Option 1 ID : **264330393517**
Option 2 ID : **264330393520**
Option 3 ID : **264330393519**
Option 4 ID : **264330393518**
Status : **Answered**
Chosen Option : **3**

Q.7 **Select the option that expresses the given sentence in active voice.**
The cake had been baked by Sarah.

Ans
✗ 1. Sarah bakes the cake.
✓ 2. Sarah had baked the cake.
✗ 3. Sarah has been baking the cake.
✗ 4. Sarah will bake the cake.

Question ID : **264330164368**
Option 1 ID : **264330644684**
Option 2 ID : **264330644685**
Option 3 ID : **264330644683**
Option 4 ID : **264330644686**
Status : **Answered**
Chosen Option : **2**

Adda247

Adda247 GET IT ON Google Play

Q.8 **The following sentence has been split into four segments. Identify the segment that contains a grammatical error.**

In October, / they will have lived / in San Francisco /for five years.

Ans
✗ 1. In October
✗ 2. in San Francisco
✗ 3. for five years
✓ 4. they will have lived

Question ID : **264330102133**
Option 1 ID : **264330401000**
Option 2 ID : **264330400997**
Option 3 ID : **264330400998**
Option 4 ID : **264330400999**
Status : **Answered**
Chosen Option : **4**

Q.9 **Select the option that expresses the given sentence in active voice.**

The data was not analysed by the researchers carefully.

Ans
✗ 1. The researchers have not analysed the data carefully.
✗ 2. The researchers had not analysed the data carefully.
✓ 3. The researchers did not analyse the data carefully.
✗ 4. The researchers do not analyse the data carefully.

Question ID : **264330164187**
Option 1 ID : **264330643995**
Option 2 ID : **264330643996**
Option 3 ID : **264330643997**
Option 4 ID : **264330643998**
Status : **Answered**
Chosen Option : **3**

Q.10 **Select the most appropriate option to fill in the blank.**
I _____ to the hope that he's still alive.

Ans
✗ 1. grab
✗ 2. take
✗ 3. hold
✓ 4. cling

Question ID : **264330168336**
Option 1 ID : **264330660207**
Option 2 ID : **264330660209**
Option 3 ID : **264330660208**
Option 4 ID : **264330660210**
Status : **Answered**
Chosen Option : **3**

Adda247 GET IT ON Google Play

Q.11 Select the option that expresses the given sentence in active voice.

The car is being driven by a young boy.

Ans
1. A young boy drives the car.
2. A young boy was driving the car.
3. A young boy has driven the car.
4. A young boy is driving the car. ✔

Question ID : **264330164185**
Option 1 ID : **264330643990**
Option 2 ID : **264330643987**
Option 3 ID : **264330643989**
Option 4 ID : **264330643988**
Status : **Answered**
Chosen Option : **4**

Q.12 The following sentence has been split into four segments. Identify the segment that contains a grammatical error.
Arpit and Barkha went /for Zumba / classes these / days.

Ans
1. Arpit and Barkha went ✔
2. days
3. for Zumba
4. classes these

Question ID : **264330139392**
Option 1 ID : **264330546015**
Option 2 ID : **264330546018**
Option 3 ID : **264330546016**
Option 4 ID : **264330546017**
Status : **Answered**
Chosen Option : **1**

Q.13 Select the most appropriate idiom for the given situation focusing on the underlined segment.

You are wasting time by <u>arguing just for the sake of argument and that too just the opposite</u> of what we confirm.

Ans
1. Beat around the bush
2. Play devil's advocate ✔
3. Throw caution to the wind
4. The devil is in the details

Question ID : **264330163408**
Option 1 ID : **264330640911**
Option 2 ID : **264330640913**
Option 3 ID : **264330640914**
Option 4 ID : **264330640912**
Status : **Answered**
Chosen Option : **1**

Adda247 GET IT ON Google Play

Q.14 **Select the option that expresses the given sentence in indirect speech.**
He said, "I have never seen anything like that before".

Ans
✗ 1. He said that he didn't see anything like that before.
✓ 2. He said that he had never seen anything like that before.
✗ 3. He said that he has never seen anything like that before.
✗ 4. He said that he was never seen anything like that before.

Question ID : **264330139228**
Option 1 ID : **264330545448**
Option 2 ID : **264330545450**
Option 3 ID : **264330545447**
Option 4 ID : **264330545449**
Status : **Answered**
Chosen Option : **2**

Q.15 **Select the option that expresses the given sentence in passive voice.**
Open the door for your brother.

Ans
✓ 1. Let the door be opened for your brother.
✗ 2. Let the door opened for your brother.
✗ 3. Let the door be open for your brother.
✗ 4. Let the door been opened for your brother.

Question ID : **264330137231**
Option 1 ID : **264330537555**
Option 2 ID : **264330537558**
Option 3 ID : **264330537556**
Option 4 ID : **264330537557**
Status : **Answered**
Chosen Option : **1**

Q.16 **Sentences of a paragraph are given below in jumbled order. Arrange the sentences in the correct order to form a meaningful and coherent paragraph.**
A.The rupee's recent decline is primarily owing to high crude oil prices, a strong dollar abroad and international capital outflows.
B.The value of the Indian rupee in relation to the US dollar is determined by supply and demand.
C.If a country imports more than it exports, the demand for the dollar exceeds the supply, and the domestic currency, such as the Indian rupee, depreciates against the dollar.
D.When the US dollar is in strong demand, the Indian rupee falls in value, and vice versa.

Ans
✗ 1. BADC
✓ 2. BDCA
✗ 3. CDBA
✗ 4. CABD

Question ID : **26433097523**
Option 1 ID : **264330382766**
Option 2 ID : **264330382768**
Option 3 ID : **264330382765**
Option 4 ID : **264330382767**
Status : **Answered**
Chosen Option : **2**

Adda247 GET IT ON Google Play

Q.17 **The following sentence has been split into four segments. Identify the segment that contains a grammatical error.**

Sheetal always became nervous / whenever she gets instructions / from her Physics / teacher at the lab.

Ans
- ✗ 1. from her Physics
- ✗ 2. whenever she gets instructions
- ✓ 3. Sheetal always became nervous
- ✗ 4. teacher at the lab

Question ID : **26433094750**
Option 1 ID : **264330371835**
Option 2 ID : **264330371834**
Option 3 ID : **264330371833**
Option 4 ID : **264330371836**
Status : **Answered**
Chosen Option : **3**

Q.18 **Select the most appropriate synonym of the given word.**
Unique

Ans
- ✓ 1. Distinctive
- ✗ 2. Common
- ✗ 3. Wavy
- ✗ 4. Kind

Question ID : **264330164166**
Option 1 ID : **264330643915**
Option 2 ID : **264330643916**
Option 3 ID : **264330643917**
Option 4 ID : **264330643918**
Status : **Marked For Review**
Chosen Option : **3**

Q.19 **Select the option that expresses the given sentence in passive voice.**
Who taught you English?

Ans
- ✗ 1. English taught you who?
- ✗ 2. Who was your English teacher?
- ✓ 3. By whom was English taught to you?
- ✗ 4. By whom was you taught English?

Question ID : **264330134138**
Option 1 ID : **264330525575**
Option 2 ID : **264330525576**
Option 3 ID : **264330525578**
Option 4 ID : **264330525577**
Status : **Answered**
Chosen Option : **4**

Adda247 GET IT ON Google Play

Q.20 Select the option that expresses the given sentence in reported speech.

"Let there be fresh elections," the committee proposed.

Ans
1. The committee would propose that the elections should be fresh.
2. The committee proposed that there should be fresh elections.
3. The committee was for fresh elections.
4. The committee suggested to there be conduct fresh elections.

Question ID : **264330164600**
Option 1 ID : **264330645583**
Option 2 ID : **264330645584**
Option 3 ID : **264330645585**
Option 4 ID : **264330645586**
Status : **Answered**
Chosen Option : **2**

Q.21 Select the most appropriate ANTONYM of the given word.
Generous

Ans
1. Charitable
2. Greedy
3. Altruist
4. Kind

Question ID : **264330168134**
Option 1 ID : **264330659411**
Option 2 ID : **264330659414**
Option 3 ID : **264330659412**
Option 4 ID : **264330659413**
Status : **Answered**
Chosen Option : **2**

Q.22 Select the most appropriate option that can substitute the underlined segment in the given sentence.
I asked <u>to my brother to get</u> my air tickets booked.

Ans
1. for my brother get
2. for my brother to get
3. my brother to get
4. to my brother get

Question ID : **264330117258**
Option 1 ID : **264330461092**
Option 2 ID : **264330461091**
Option 3 ID : **264330461090**
Option 4 ID : **264330461089**
Status : **Answered**
Chosen Option : **3**

Adda247 GET IT ON Google Play

Q.23 **Select the most appropriate synonym of the underlined word in the following sentence.**
The <u>disgruntled</u> passengers were discussing the matter with the authorities.

Ans
1. Contented
2. Annoyed ✔
3. Capricious
4. Tortured

Question ID : **264330168125**
Option 1 ID : **264330659381**
Option 2 ID : **264330659382**
Option 3 ID : **264330659380**
Option 4 ID : **264330659379**
Status : **Answered**
Chosen Option : **2**

Q.24 **The following sentence has been split into four segments. Identify the segment that contains a grammatical error.**
She can't come for lunch / with you. / She'll do some / training in the gym.

Ans
1. She can't come for lunch
2. with you
3. She'll do some ✔
4. training in the gym

Question ID : **264330120566**
Option 1 ID : **264330472507**
Option 2 ID : **264330472509**
Option 3 ID : **264330472510**
Option 4 ID : **264330472508**
Status : **Answered**
Chosen Option : **4**

Q.25 **Sentences of a paragraph are given below. While the first and the last sentences (S1 and S6) are in the correct order, the sentences in between are jumbled up. Arrange the sentences in the correct order to form a meaningful and coherent paragraph.**
S1. Ferdinand Verbiest designed the first working steam-powered vehicle in China in 1672.
A. Locomotive acts was introduced in 1865.
B. It was around 65 cm long for the Chinese emperor.
C. Nicolas Joseph Cugnot has the credit for developing the first automobile in 1769.
D. Richard Trevithick demonstrated the first steam-powered road vehicle.
S6. Pyreolophore is the name of the world's first internal combustion engine.

Ans
1. CDAB
2. DABC
3. BCDA ✔
4. ADBC

Question ID : **264330117276**
Option 1 ID : **264330461163**
Option 2 ID : **264330461164**
Option 3 ID : **264330461162**
Option 4 ID : **264330461161**
Status : **Answered**
Chosen Option : **3**

Adda247 GET IT ON Google Play

Q.26 **The following sentence has been divided into parts. One of them may contain an error. Select the part that contains the error from the given options.**
He is famous / about his research / in the field of / astrophysics.

Ans
✗ 1. He is famous
✗ 2. in the field of
✓ 3. about his research
✗ 4. astrophysics.

Question ID : **264330164241**
Option 1 ID : **264330644195**
Option 2 ID : **264330644197**
Option 3 ID : **264330644196**
Option 4 ID : **264330644198**
Status : **Answered**
Chosen Option : **3**

Q.27 **The following sentence has been split into four segments. Identify the segment that contains a grammatical error.**
They missed their train / because they were waiting /on wrong platform. / They were on platform 3 instead of platform 8.

Ans
✓ 1. On wrong platform
✗ 2. They were on platform 3 instead of platform 8
✗ 3. Because they were waiting
✗ 4. They missed their train

Question ID : **264330122585**
Option 1 ID : **264330480465**
Option 2 ID : **264330480466**
Option 3 ID : **264330480464**
Option 4 ID : **264330480463**
Status : **Answered**
Chosen Option : **4**

Q.28 **Select the most appropriate option that can substitute the underlined segment in the given sentence.**

The rural households in many of the developing countries <u>don't have fully fictional tap water</u> connections.

Ans
✓ 1. don't have fully functional tap water
✗ 2. don't have fully devotional tap water
✗ 3. don't have fully erosional tap water
✗ 4. don't have fully revisional tap water

Question ID : **264330100994**
Option 1 ID : **264330396521**
Option 2 ID : **264330396524**
Option 3 ID : **264330396523**
Option 4 ID : **264330396522**
Status : **Answered**
Chosen Option : **1**

Adda247 GET IT ON Google Play

Q.29 **Select the most appropriate option that can substitute the underlined segment in the given sentence.**

The thief who had been accused for the bank theft was later acquitted because of lack of evidence.

Ans
1. accusing for the bank theft was
2. accused of the bank theft was ✔
3. accusing of the bank theft was
4. accused in the bank theft was

Question ID : **264330100998**
Option 1 ID : **264330396540**
Option 2 ID : **264330396539**
Option 3 ID : **264330396538**
Option 4 ID : **264330396537**
Status : **Answered**
Chosen Option : **2**

Q.30 **Select the most appropriate option that can substitute the underlined segment in the given sentence.**
He looked at me happily when I interrupted him.

Ans
1. hardly
2. angrily ✔
3. surprisingly
4. suddenly

Question ID : **264330120556**
Option 1 ID : **264330472468**
Option 2 ID : **264330472467**
Option 3 ID : **264330472470**
Option 4 ID : **264330472469**
Status : **Answered**
Chosen Option : **2**

Q.31 **Select the most appropriate option that can substitute the underlined segment in the given sentence.**
She is strictly advised to be on bed for three weeks lest she would fall sick again.

Ans
1. lest she should fall sick again ✔
2. lest she shall fall sick again
3. lest she can fall sick again
4. lest she will fall sick again

Question ID : **264330117271**
Option 1 ID : **264330461143**
Option 2 ID : **264330461142**
Option 3 ID : **264330461141**
Option 4 ID : **264330461144**
Status : **Answered**
Chosen Option : **1**

Adda247 GET IT ON Google Play

Q.32 **Select the most appropriate option that substitute the underlined segment in the given sentence. If there is no need to substitute it, select 'No substitution required'.**

No woman would be pleased if you said that she did not know the difference <u>in good and bad</u> dressing.

Ans
1. into good and bad
2. among good and bad
3. No substitution required
4. between good and bad ✔

Question ID : **264330101276**
Option 1 ID : **264330397649**
Option 2 ID : **264330397651**
Option 3 ID : **264330397652**
Option 4 ID : **264330397650**
Status : **Answered**
Chosen Option : **4**

Q.33 **Select the most appropriate option that can substitute the underlined segment in the given sentence. If there is no need to substitute it, select 'No substitution'.**
Harsha is the tallest <u>than all the other boys</u> in his colony.

Ans
1. than some other boys
2. than any boy
3. no substitution
4. of all the boys ✔

Question ID : **264330132828**
Option 1 ID : **264330520400**
Option 2 ID : **264330520401**
Option 3 ID : **264330520402**
Option 4 ID : **264330520399**
Status : **Marked For Review**
Chosen Option : **4**

Q.34 **Select the option that expresses the following sentence in active voice.**
The winner of the competition was announced by them.

Ans
1. They have announced the competition winner.
2. They announced a winner in the competition.
3. They announced the winner of the competition. ✔
4. Announcement of the winner of the competition by them.

Question ID : **264330168111**
Option 1 ID : **264330659324**
Option 2 ID : **264330659326**
Option 3 ID : **264330659325**
Option 4 ID : **264330659323**
Status : **Answered**
Chosen Option : **2**

Adda247 GET IT ON Google Play

Q.35 Select the option that expresses the given sentence in reported speech.
He asked whether he should lock the car or leave it.

Ans
1. He said, "Shall I locked the car or leave it unlocked?"
2. He said, "Shall I lock the car or leave it unlocked?"
3. He said, "Shall he locks the car or leave it unlocked?"
4. He said, "Shall he locked the car or leave it unlocked?"

Question ID : **264330137438**
Option 1 ID : **264330538380**
Option 2 ID : **264330538381**
Option 3 ID : **264330538379**
Option 4 ID : **264330538382**
Status : **Answered**
Chosen Option : **2**

Q.36 Select the most appropriate option to substitute the underlined segment in the given sentence.

<u>Newton found out that</u> the force of gravitation makes the apples fall.

Ans
1. Newton registered that
2. Newton popularised that
3. Newton invented that
4. Newton discovered that

Question ID : **26433093477**
Option 1 ID : **264330367134**
Option 2 ID : **264330367136**
Option 3 ID : **264330367133**
Option 4 ID : **264330367135**
Status : **Answered**
Chosen Option : **4**

Q.37 Select the most appropriate synonym of the word given in the brackets to fill in the blank.
Students should be _____ (sincere) in their studies.

Ans
1. serious
2. literal
3. factual
4. legit

Question ID : **264330165024**
Option 1 ID : **264330647226**
Option 2 ID : **264330647224**
Option 3 ID : **264330647223**
Option 4 ID : **264330647225**
Status : **Answered**
Chosen Option : **1**

Adda247 GET IT ON Google Play

Q.38 The abstract noun form of 'act' is 'action'. Similarly, the abstract noun form of 'wide' will be:

Ans
1. wisdom ✗
2. width ✓
3. wideness ✗
4. widespread ✗

Question ID : **264330120525**
Option 1 ID : **264330472351**
Option 2 ID : **264330472353**
Option 3 ID : **264330472352**
Option 4 ID : **264330472354**
Status : **Answered**
Chosen Option : **3**

Q.39 Select the option that expresses the given sentence in indirect speech.
Riya said to me, "I am happy to see you."

Ans
1. Riya told me that she was happy to see you. ✗
2. Riya told me that she was happy to see me. ✓
3. Riya told me that she is happy to see you. ✗
4. Riya told me that she is happy to see me. ✗

Question ID : **264330164292**
Option 1 ID : **264330644383**
Option 2 ID : **264330644385**
Option 3 ID : **264330644384**
Option 4 ID : **264330644386**
Status : **Answered**
Chosen Option : **2**

Q.40 Select the most appropriate synonym of the given word.
Acquisitive

Ans
1. Critical ✗
2. Aspiring ✗
3. Eager ✓
4. Apathetic ✗

Question ID : **264330165244**
Option 1 ID : **264330648076**
Option 2 ID : **264330648075**
Option 3 ID : **264330648078**
Option 4 ID : **264330648077**
Status : **Marked For Review**
Chosen Option : **3**

Adda247

Adda247 GET IT ON Google Play

Q.41 Select the most appropriate option to fill in the blank.

MS Dhoni was _____ with a natural talent for cricket.

Ans
1. owned
2. found
3. entrusted
4. endowed

Question ID : **26433098894**
Option 1 ID : **264330388231**
Option 2 ID : **264330388230**
Option 3 ID : **264330388232**
Option 4 ID : **264330388229**
Status : **Answered**
Chosen Option : **4**

Q.42 The following sentence has been split into four segments. Identify the segment that contains a grammatical error.
We have to go / under the books if / we want to pass / the board exams this year.

Ans
1. under the books if
2. We have to go
3. we want to pass
4. the board exams this year

Question ID : **264330139099**
Option 1 ID : **264330545004**
Option 2 ID : **264330545003**
Option 3 ID : **264330545005**
Option 4 ID : **264330545006**
Status : **Answered**
Chosen Option : **2**

Q.43 Select the most appropriate meaning of the given idiom.
Read between the lines.

Ans
1. Read text in an unknown language
2. Look for implied meaning
3. Misunderstand a message
4. Read a poem

Question ID : **264330168284**
Option 1 ID : **264330660006**
Option 2 ID : **264330660003**
Option 3 ID : **264330660004**
Option 4 ID : **264330660005**
Status : **Answered**
Chosen Option : **2**

Adda247 GET IT ON Google Play

Q.44 **Select the most appropriate option that can substitute the underlined segment in the given sentence.**
The list of wedding <u>guests are kept there, in</u> the table.

Ans
✗ 1. wedding guests are kept there on
✗ 2. wedding guests kept there on
✓ 3. wedding guests is kept there, on
✗ 4. wedding guests is kept there in

Question ID : **264330117266**
Option 1 ID : **264330461121**
Option 2 ID : **264330461124**
Option 3 ID : **264330461123**
Option 4 ID : **264330461122**
Status : **Answered**
Chosen Option : **3**

Q.45 **Select the most appropriate ANTONYM of the given word.**
Modest

Ans
✓ 1. Arrogant
✗ 2. Generous
✗ 3. Humble
✗ 4. Unpretentious

Question ID : **264330168136**
Option 1 ID : **264330659421**
Option 2 ID : **264330659420**
Option 3 ID : **264330659419**
Option 4 ID : **264330659422**
Status : **Answered**
Chosen Option : **1**

Q.46 **Select the most appropriate option that can substitute the underlined segment in the given sentence.**
If <u>it will rain tomorrow</u>, I will be on leave.

Ans
✗ 1. it doesn't rain tomorrow
✓ 2. it rains tomorrow
✗ 3. it will be raining tomorrow
✗ 4. it will not rain tomorrow

Question ID : **264330117263**
Option 1 ID : **264330461110**
Option 2 ID : **264330461109**
Option 3 ID : **264330461112**
Option 4 ID : **264330461111**
Status : **Answered**
Chosen Option : **2**

Adda247

Adda247 GET IT ON Google Play

Q.47 Select the option that expresses the given sentence in reported speech.
My friend said, "I am going to travel to Europe next month".

Ans
1. My friend says that he is going to travel to Europe next month.
2. My friend had said that he would travel to Europe the following month.
3. My friend said that he will travel to Europe next month.
4. My friend said that he was going to travel to Europe the following month.

Question ID : **264330137492**
Option 1 ID : **264330538587**
Option 2 ID : **264330538588**
Option 3 ID : **264330538590**
Option 4 ID : **264330538589**
Status : **Answered**
Chosen Option : **4**

Q.48 Select the most appropriate idiom for the given phrase.

Completely mistaken

Ans
1. Though thick and thin
2. Bite the bullet
3. All wet
4. Hunger pangs

Question ID : **264330157061**
Option 1 ID : **264330615617**
Option 2 ID : **264330615618**
Option 3 ID : **264330615616**
Option 4 ID : **264330615615**
Status : **Answered**
Chosen Option : **3**

Q.49 Select the most appropriate synonym of the given word.
Anguish

Ans
1. Gain
2. Obtain
3. Restrain
4. Pain

Question ID : **264330168265**
Option 1 ID : **264330659929**
Option 2 ID : **264330659930**
Option 3 ID : **264330659927**
Option 4 ID : **264330659928**
Status : **Answered**
Chosen Option : **4**

Adda247

Adda247 GET IT ON Google Play

Q.50 **Select the most appropriate synonym of the bracketed word in the following sentence to fill in the blank.**

We are expecting a _____ narrative from the writer about his childhood. (intelligible)

Ans
✗ 1. written
✓ 2. lucid
✗ 3. historical
✗ 4. disorderly

Question ID : **264330163275**
Option 1 ID : **264330640411**
Option 2 ID : **264330640412**
Option 3 ID : **264330640413**
Option 4 ID : **264330640414**
Status : **Answered**
Chosen Option : **2**

Q.51 **Select the most appropriate option to fill in the blank.**

Although he is a calm person most of the time, he occasionally loses his _____.

Ans
✗ 1. calm
✗ 2. anger
✗ 3. anxiety
✓ 4. temper

Question ID : **26433098903**
Option 1 ID : **264330388267**
Option 2 ID : **264330388265**
Option 3 ID : **264330388266**
Option 4 ID : **264330388268**
Status : **Answered**
Chosen Option : **4**

Q.52 **The following sentence has been divided into segments. One of them may contain an error. Select the segment that contains the error from the given options. If you don't find any error, mark 'No error' as your answer.**

Two people were / fighting to each other / for no reason.

Ans
✗ 1. for no reason.
✓ 2. fighting to each other
✗ 3. No Error
✗ 4. Two people were

Question ID : **26433096144**
Option 1 ID : **264330377347**
Option 2 ID : **264330377346**
Option 3 ID : **264330377348**
Option 4 ID : **264330377345**
Status : **Answered**
Chosen Option : **2**

Adda247 GET IT ON Google Play

Q.53 **Select the most appropriate meaning of the underlined idiom.**
He escaped the train disaster by the skin of his teeth.

Ans
✗ 1. By a huge margin
✓ 2. By a very narrow margin
✗ 3. Entrust someone with everything
✗ 4. Inconsistency in statements

Question ID : **264330164279**
Option 1 ID : **264330644339**
Option 2 ID : **264330644341**
Option 3 ID : **264330644342**
Option 4 ID : **264330644340**
Status : **Answered**
Chosen Option : **2**

Q.54 **Select the option that expresses the given sentence in passive voice.**
Why has Utpal injured my pet dogs?

Ans
✓ 1. Why have my pet dogs been injured by Utpal?
✗ 2. Why did been my pet dogs injured by Utpal?
✗ 3. Why had my pet dogs been injured by Utpal?
✗ 4. Why has my pet dogs been injured by Utpal?

Question ID : **264330164622**
Option 1 ID : **264330645667**
Option 2 ID : **264330645670**
Option 3 ID : **264330645669**
Option 4 ID : **264330645668**
Status : **Answered**
Chosen Option : **1**

Q.55 **Select the most appropriate option that can substitute the underlined segment in the given sentence. If there is no need to substitute it, select 'No substitution.'**
In the jungle, they encountered a school of lions .

Ans
✓ 1. pride of lions
✗ 2. sloth of lions
✗ 3. pack of lions
✗ 4. No substitution

Question ID : **264330120519**
Option 1 ID : **264330472328**
Option 2 ID : **264330472329**
Option 3 ID : **264330472327**
Option 4 ID : **264330472330**
Status : **Answered**
Chosen Option : **1**

Adda247

Adda247 GET IT ON Google Play

Q.56 Select the option that expresses the given sentence in reported speech.
He said to me, "How are you now?"

Ans
1. He asked me that how I was now.
2. He asked me If I was well then.
3. He asked me how was I then.
4. He asked me how I was then. ✔

Question ID : **264330135874**
Option 1 ID : **264330532362**
Option 2 ID : **264330532359**
Option 3 ID : **264330532360**
Option 4 ID : **264330532361**
Status : **Answered**
Chosen Option : **4**

Q.57 Select the option that expresses the given sentence in passive voice.
Priyanka edits the school magazine.

Ans
1. The school magazine is edited by Priyanka. ✔
2. The school magazine were edited by Priyanka.
3. The school magazine is edit by Priyanka.
4. The school magazine was edited by Priyanka.

Question ID : **264330137230**
Option 1 ID : **264330537553**
Option 2 ID : **264330537554**
Option 3 ID : **264330537552**
Option 4 ID : **264330537551**
Status : **Answered**
Chosen Option : **1**

Q.58 Select the word that fills in the blank correctly and completes the following sentence meaningfully.
In order to attract new readers and increase sales, the publishers of Stephen Hawking's books have asked a few scientists to rewrite some of his books and _____ them _____ so non-science readers can understand them.

Ans
1. dig, in
2. beat, in
3. dumb, down ✔
4. push, down

Question ID : **264330139101**
Option 1 ID : **264330545011**
Option 2 ID : **264330545014**
Option 3 ID : **264330545013**
Option 4 ID : **264330545012**
Status : **Answered**
Chosen Option : **4**

Adda247 GET IT ON Google Play

Q.59 Select the option that changes the voice of the following sentence.

The newlywed couple has bought a new house in Delhi.

Ans
1. A new house in Delhi was being bought by the newlywed couple.
2. A new house in Delhi have been bought by the newlywed couple.
3. A new house in Delhi has been bought by the newlywed couple.
4. A new house in Delhi was bought by the newlywed couple.

Question ID : **264330164606**
Option 1 ID : **264330645610**
Option 2 ID : **264330645607**
Option 3 ID : **264330645609**
Option 4 ID : **264330645608**
Status : **Answered**
Chosen Option : **3**

Q.60 Select the most appropriate ANTONYM of the given word.
Comprehensive

Ans
1. Complete
2. Superficial
3. Through
4. Exhaustive

Question ID : **264330168139**
Option 1 ID : **264330659433**
Option 2 ID : **264330659431**
Option 3 ID : **264330659434**
Option 4 ID : **264330659432**
Status : **Answered**
Chosen Option : **2**

Q.61 Select the most appropriate option to fill in the blank.

There is a special heritage for all of us in India, not an exclusive one, for none _____ exclusive when it comes to shared heritage.

Ans
1. beckons
2. have beckoned
3. beckoning
4. beckoned

Question ID : **26433092115**
Option 1 ID : **264330361782**
Option 2 ID : **264330361784**
Option 3 ID : **264330361781**
Option 4 ID : **264330361783**
Status : **Answered**
Chosen Option : **1**

Adda247 GET IT ON Google Play

Q.62 **Select the most appropriate ANTONYM of the underlined word in the following sentence.**
The performance he gave was truly marvellous.

Ans
✔ 1. Terrible
✘ 2. Mesmerising
✘ 3. Interesting
✘ 4. Long

Question ID : **264330164309**
Option 1 ID : **264330644454**
Option 2 ID : **264330644453**
Option 3 ID : **264330644451**
Option 4 ID : **264330644452**
Status : **Answered**
Chosen Option : **1**

Q.63 **Select the option that expresses the given sentence in direct speech.**
Tara asked whether we would come for the company meeting.

Ans
✘ 1. Tara say, "Will you come for the company meeting?"
✘ 2. Tara said, "Will you came for the company meeting?"
✔ 3. Tara said, "Will you come for the company meeting?"
✘ 4. Tara says, "Would you comes for the company meeting?"

Question ID : **264330135987**
Option 1 ID : **264330532792**
Option 2 ID : **264330532793**
Option 3 ID : **264330532791**
Option 4 ID : **264330532794**
Status : **Answered**
Chosen Option : **3**

Q.64 **Select the most appropriate option that can substitute the underlined segment in the given sentence.**

The politician, along with the newsmen, are expected shortly.

Ans
✘ 1. am expected shortly
✘ 2. were expected shortly
✘ 3. has expected shortly
✔ 4. is expected shortly

Question ID : **264330117114**
Option 1 ID : **264330460525**
Option 2 ID : **264330460527**
Option 3 ID : **264330460528**
Option 4 ID : **264330460526**
Status : **Answered**
Chosen Option : **4**

Adda247 GET IT ON Google Play

Q.65 Choose the most suitable idiom for the given situation.
Your friend has already told me everything about your secret surprise that you were planning for the last two weeks.

Ans
✗ 1. Behind closed doors
✓ 2. To spill the beans
✗ 3. To keep something under your hat
✗ 4. My lips are sealed

Question ID : **264330135903**
Option 1 ID : **264330532470**
Option 2 ID : **264330532469**
Option 3 ID : **264330532467**
Option 4 ID : **264330532468**
Status : **Answered**
Chosen Option : **2**

Comprehension:

In the following passage, some words have been deleted. Read the passage carefully and select the most appropriate option to fill in each blank.
The French (1)_____ was a period of great social and political upheaval in France that lasted from 1789 to 1799. It (2) _____ with the storming of the Bastille, a symbol of royal tyranny, and culminated in the rise of Napoleon Bonaparte as the dominant figure in French politics. The Revolution brought about sweeping changes to French society, including the (3) _____ of the monarchy, the establishment of a democratic republic, and the (4) _____ of many feudal privileges. Despite its many achievements, however, the Revolution was also characterised by violence, terror, and political (5) _____.

SubQuestion No : 66

Q.66 Select the most appropriate option to fill in blank 1.

Ans
✗ 1. Recuperation
✗ 2. Uprising
✗ 3. Mutiny
✓ 4. Revolution

Question ID : **264330165109**
Option 1 ID : **264330647560**
Option 2 ID : **264330647561**
Option 3 ID : **264330647562**
Option 4 ID : **264330647559**
Status : **Answered**
Chosen Option : **4**

Adda247

Adda247 GET IT ON Google Play

Comprehension:

In the following passage, some words have been deleted. Read the passage carefully and select the most appropriate option to fill in each blank.
The French (1)_____ was a period of great social and political upheaval in France that lasted from 1789 to 1799. It (2) _____ with the storming of the Bastille, a symbol of royal tyranny, and culminated in the rise of Napoleon Bonaparte as the dominant figure in French politics. The Revolution brought about sweeping changes to French society, including the (3) _____ of the monarchy, the establishment of a democratic republic, and the (4) _____ of many feudal privileges. Despite its many achievements, however, the Revolution was also characterised by violence, terror, and political (5) _____.

SubQuestion No : 67

Q.67 Select the most appropriate option to fill in blank 2.

Ans
✗ 1. hesitated
✗ 2. concluded
✓ 3. commenced
✗ 4. intervened

Question ID : **264330165110**
Option 1 ID : **264330647565**
Option 2 ID : **264330647563**
Option 3 ID : **264330647566**
Option 4 ID : **264330647564**
Status : **Answered**
Chosen Option : **2**

Comprehension:

In the following passage, some words have been deleted. Read the passage carefully and select the most appropriate option to fill in each blank.
The French (1)_____ was a period of great social and political upheaval in France that lasted from 1789 to 1799. It (2) _____ with the storming of the Bastille, a symbol of royal tyranny, and culminated in the rise of Napoleon Bonaparte as the dominant figure in French politics. The Revolution brought about sweeping changes to French society, including the (3) _____ of the monarchy, the establishment of a democratic republic, and the (4) _____ of many feudal privileges. Despite its many achievements, however, the Revolution was also characterised by violence, terror, and political (5) _____.

SubQuestion No : 68

Q.68 Select the most appropriate option to fill in blank 3.

Ans
✗ 1. restoration
✗ 2. preservation
✗ 3. continuation
✓ 4. abolition

Question ID : **264330165111**
Option 1 ID : **264330647567**
Option 2 ID : **264330647570**
Option 3 ID : **264330647568**
Option 4 ID : **264330647569**
Status : **Answered**
Chosen Option : **4**

Adda247 GET IT ON Google Play

Comprehension:

In the following passage, some words have been deleted. Read the passage carefully and select the most appropriate option to fill in each blank.
The French (1)_____ was a period of great social and political upheaval in France that lasted from 1789 to 1799. It (2) _____ with the storming of the Bastille, a symbol of royal tyranny, and culminated in the rise of Napoleon Bonaparte as the dominant figure in French politics. The Revolution brought about sweeping changes to French society, including the (3) _____ of the monarchy, the establishment of a democratic republic, and the (4) _____ of many feudal privileges. Despite its many achievements, however, the Revolution was also characterised by violence, terror, and political (5) _____.

SubQuestion No : 69

Q.69 Select the most appropriate option to fill in blank 4.

Ans
✗ 1. exaggeration
✗ 2. amplification
✗ 3. maintenance
✓ 4. elimination

Question ID : **264330165112**
Option 1 ID : **264330647574**
Option 2 ID : **264330647573**
Option 3 ID : **264330647571**
Option 4 ID : **264330647572**
Status : **Answered**
Chosen Option : **1**

Comprehension:

In the following passage, some words have been deleted. Read the passage carefully and select the most appropriate option to fill in each blank.
The French (1)_____ was a period of great social and political upheaval in France that lasted from 1789 to 1799. It (2) _____ with the storming of the Bastille, a symbol of royal tyranny, and culminated in the rise of Napoleon Bonaparte as the dominant figure in French politics. The Revolution brought about sweeping changes to French society, including the (3) _____ of the monarchy, the establishment of a democratic republic, and the (4) _____ of many feudal privileges. Despite its many achievements, however, the Revolution was also characterised by violence, terror, and political (5) _____.

SubQuestion No : 70

Q.70 Select the most appropriate option to fill in blank 5.

Ans
✗ 1. reconciliation
✗ 2. harmony
✗ 3. stability
✓ 4. upheaval

Question ID : **264330165113**
Option 1 ID : **264330647578**
Option 2 ID : **264330647576**
Option 3 ID : **264330647575**
Option 4 ID : **264330647577**
Status : **Marked For Review**
Chosen Option : **2**

Adda247 GET IT ON Google Play

Comprehension:

In the following passage, some words have been deleted. Read the passage carefully and select the most appropriate option to fill in each blank.

The left handed pages (1)_____ for the student to use individually, but they may of course be used by the (2)_____ as a source of ideas and information on which to base a lesson. The student then has the left-hand page as a/an (3)_____ of what has been taught and can refer to it in the (4)_____. The exercises can be done (5)_____, in class or as homework.

SubQuestion No : 71

Q.71 Select the most appropriate option to fill in blank no.1.

Ans
✗ 1. wrote
✗ 2. write
✓ 3. are written
✗ 4. written

Question ID : **264330167903**
Option 1 ID : **264330658531**
Option 2 ID : **264330658534**
Option 3 ID : **264330658532**
Option 4 ID : **264330658533**
Status : **Answered**
Chosen Option : **3**

Comprehension:

In the following passage, some words have been deleted. Read the passage carefully and select the most appropriate option to fill in each blank.

The left handed pages (1)_____ for the student to use individually, but they may of course be used by the (2)_____ as a source of ideas and information on which to base a lesson. The student then has the left-hand page as a/an (3)_____ of what has been taught and can refer to it in the (4)_____. The exercises can be done (5)_____, in class or as homework.

SubQuestion No : 72

Q.72 Select the most appropriate option to fill in blank no.2.

Ans
✗ 1. musician
✗ 2. artist
✗ 3. student
✓ 4. teacher

Question ID : **264330167904**
Option 1 ID : **264330658538**
Option 2 ID : **264330658535**
Option 3 ID : **264330658536**
Option 4 ID : **264330658537**
Status : **Answered**
Chosen Option : **4**

Adda247 GET IT ON Google Play

Comprehension:

In the following passage, some words have been deleted. Read the passage carefully and select the most appropriate option to fill in each blank.

The left handed pages (1)_____ for the student to use individually, but they may of course be used by the (2)_____ as a source of ideas and information on which to base a lesson. The student then has the left-hand page as a/an (3)_____ of what has been taught and can refer to it in the (4)_____. The exercises can be done (5)_____, in class or as homework.

SubQuestion No : 73

Q.73 Select the most appropriate option to fill in blank no.3.

Ans
✗ 1. illustration
✓ 2. record
✗ 3. anecdote
✗ 4. allusion

Question ID : **264330167905**
Option 1 ID : **264330658541**
Option 2 ID : **264330658540**
Option 3 ID : **264330658542**
Option 4 ID : **264330658539**
Status : **Answered**
Chosen Option : **2**

Comprehension:

In the following passage, some words have been deleted. Read the passage carefully and select the most appropriate option to fill in each blank.

The left handed pages (1)_____ for the student to use individually, but they may of course be used by the (2)_____ as a source of ideas and information on which to base a lesson. The student then has the left-hand page as a/an (3)_____ of what has been taught and can refer to it in the (4)_____. The exercises can be done (5)_____, in class or as homework.

SubQuestion No : 74

Q.74 Select the most appropriate option to fill in blank no.4.

Ans
✗ 1. past
✗ 2. progression
✓ 3. future
✗ 4. lecture

Question ID : **264330167906**
Option 1 ID : **264330658543**
Option 2 ID : **264330658544**
Option 3 ID : **264330658545**
Option 4 ID : **264330658546**
Status : **Answered**
Chosen Option : **1**

Adda247 GET IT ON Google Play

Comprehension:

In the following passage, some words have been deleted. Read the passage carefully and select the most appropriate option to fill in each blank.

The left handed pages (1)_____ for the student to use individually, but they may of course be used by the (2)_____ as a source of ideas and information on which to base a lesson. The student then has the left-hand page as a/an (3)_____ of what has been taught and can refer to it in the (4)_____. The exercises can be done (5)_____, in class or as homework.

SubQuestion No : 75

Q.75 Select the most appropriate option to fill in blank no.5.

Ans
✗ 1. publicly
✗ 2. collaboratively
✗ 3. ideally
✓ 4. individually

Question ID : **264330167907**
Option 1 ID : **264330658547**
Option 2 ID : **264330658549**
Option 3 ID : **264330658550**
Option 4 ID : **264330658548**
Status : **Answered**
Chosen Option : **4**

Comprehension:

In the following passage, some words have been deleted. Read the passage carefully and select the most appropriate option to fill in each blank.
The service industry in India is growing 1._____. Increasing customer expectations have forced organisations in the industry to 2. _____ service innovations and explore ways to improve revenues and profitability. The hotel industry is a good example of the service business 3._____ organisations are modifying their service delivery 4._____ to attract greater number of customers. The newly emerging micro-stay segment is 5._____ space for itself in the hotel industry.

SubQuestion No : 76

Q.76 Select the most appropriate option to fill in blank No. 1.

Ans
✗ 1. marginally
✗ 2. rapid
✗ 3. slow
✓ 4. rapidly

Question ID : **264330168001**
Option 1 ID : **264330658894**
Option 2 ID : **264330658891**
Option 3 ID : **264330658893**
Option 4 ID : **264330658892**
Status : **Answered**
Chosen Option : **4**

Adda247 GET IT ON Google Play

Comprehension:

In the following passage, some words have been deleted. Read the passage carefully and select the most appropriate option to fill in each blank.
The service industry in India is growing 1._____. Increasing customer expectations have forced organisations in the industry to 2. _____ service innovations and explore ways to improve revenues and profitability. The hotel industry is a good example of the service business 3._____ organisations are modifying their service delivery 4._____ to attract greater number of customers. The newly emerging micro-stay segment is 5._____ space for itself in the hotel industry.

SubQuestion No : 77

Q.77 Select the most appropriate option to fill in blank No. 2.

Ans
✔ 1. introduce
✘ 2. criticise
✘ 3. marvel
✘ 4. degenerate

Question ID : **264330168002**
Option 1 ID : **264330658897**
Option 2 ID : **264330658896**
Option 3 ID : **264330658898**
Option 4 ID : **264330658895**
Status : **Answered**
Chosen Option : **3**

Comprehension:

In the following passage, some words have been deleted. Read the passage carefully and select the most appropriate option to fill in each blank.
The service industry in India is growing 1._____. Increasing customer expectations have forced organisations in the industry to 2. _____ service innovations and explore ways to improve revenues and profitability. The hotel industry is a good example of the service business 3._____ organisations are modifying their service delivery 4._____ to attract greater number of customers. The newly emerging micro-stay segment is 5._____ space for itself in the hotel industry.

SubQuestion No : 78

Q.78 Select the most appropriate option to fill in blank No. 3.

Ans
✔ 1. where
✘ 2. which
✘ 3. whom
✘ 4. when

Question ID : **264330168003**
Option 1 ID : **264330658902**
Option 2 ID : **264330658900**
Option 3 ID : **264330658899**
Option 4 ID : **264330658901**
Status : **Answered**
Chosen Option : **1**

Adda247 GET IT ON Google Play

Comprehension:

In the following passage, some words have been deleted. Read the passage carefully and select the most appropriate option to fill in each blank.
The service industry in India is growing 1._____. Increasing customer expectations have forced organisations in the industry to 2. _____ service innovations and explore ways to improve revenues and profitability. The hotel industry is a good example of the service business 3._____ organisations are modifying their service delivery 4._____ to attract greater number of customers. The newly emerging micro-stay segment is 5._____ space for itself in the hotel industry.

SubQuestion No : 79

Q.79 Select the most appropriate option to fill in blank No. 4.

Ans
✗ 1. tastes
✓ 2. approaches
✗ 3. subjects
✗ 4. issues

Question ID : **264330168004**
Option 1 ID : **264330658905**
Option 2 ID : **264330658903**
Option 3 ID : **264330658904**
Option 4 ID : **264330658906**
Status : **Answered**
Chosen Option : **2**

Comprehension:

In the following passage, some words have been deleted. Read the passage carefully and select the most appropriate option to fill in each blank.
The service industry in India is growing 1._____. Increasing customer expectations have forced organisations in the industry to 2. _____ service innovations and explore ways to improve revenues and profitability. The hotel industry is a good example of the service business 3._____ organisations are modifying their service delivery 4._____ to attract greater number of customers. The newly emerging micro-stay segment is 5._____ space for itself in the hotel industry.

SubQuestion No : 80

Q.80 Select the most appropriate option to fill in blank No. 5.

Ans
✗ 1. deteriorating
✓ 2. generating
✗ 3. ricocheting
✗ 4. counterfeiting

Question ID : **264330168005**
Option 1 ID : **264330658910**
Option 2 ID : **264330658909**
Option 3 ID : **264330658907**
Option 4 ID : **264330658908**
Status : **Answered**
Chosen Option : **2**

Adda247 GET IT ON Google Play

Comprehension:

In the following passage, some words have been deleted. Read the passage carefully and select the most appropriate option to fill in each blank.

Everyone (1) _____ that paper is made from trees. But when one looks at trees, one cannot imagine that something as soft and (2)_____ as paper is made from a tree that is so hard and strong. Plant materials such as wood are made of fibres known as cellulose. Cellulose is the primary (3) _____ in papermaking. Raw wood is first (4) _____ into pulp, which consists of a mixture of cellulose, lignin, water and some chemicals. The pulp can be made mechanically through grinders or through chemical processes. The paper (5) _____ in this way is weak and is used to make newspapers, magazines and phonebooks.

SubQuestion No : 81

Q.81 Select the most appropriate option to fill in blank number 1.

Ans
✗ 1. admits
✗ 2. feels
✗ 3. assures
✓ 4. knows

Question ID : **264330169216**
Option 1 ID : **264330663653**
Option 2 ID : **264330663654**
Option 3 ID : **264330663651**
Option 4 ID : **264330663652**
Status : **Answered**
Chosen Option : **4**

Comprehension:

In the following passage, some words have been deleted. Read the passage carefully and select the most appropriate option to fill in each blank.

Everyone (1) _____ that paper is made from trees. But when one looks at trees, one cannot imagine that something as soft and (2)_____ as paper is made from a tree that is so hard and strong. Plant materials such as wood are made of fibres known as cellulose. Cellulose is the primary (3) _____ in papermaking. Raw wood is first (4) _____ into pulp, which consists of a mixture of cellulose, lignin, water and some chemicals. The pulp can be made mechanically through grinders or through chemical processes. The paper (5) _____ in this way is weak and is used to make newspapers, magazines and phonebooks.

SubQuestion No : 82

Q.82 Select the most appropriate option to fill in blank number 2.

Ans
✗ 1. awful
✗ 2. dashing
✗ 3. healthy
✓ 4. fragile

Question ID : **264330169217**
Option 1 ID : **264330663658**
Option 2 ID : **264330663656**
Option 3 ID : **264330663657**
Option 4 ID : **264330663655**
Status : **Answered**
Chosen Option : **4**

Adda247 GET IT ON Google Play

Comprehension:

In the following passage, some words have been deleted. Read the passage carefully and select the most appropriate option to fill in each blank.

Everyone (1) _____ that paper is made from trees. But when one looks at trees, one cannot imagine that something as soft and (2)_____ as paper is made from a tree that is so hard and strong. Plant materials such as wood are made of fibres known as cellulose. Cellulose is the primary (3) _____ in papermaking. Raw wood is first (4) _____ into pulp, which consists of a mixture of cellulose, lignin, water and some chemicals. The pulp can be made mechanically through grinders or through chemical processes. The paper (5) _____ in this way is weak and is used to make newspapers, magazines and phonebooks.

SubQuestion No : 83

Q.83 Select the most appropriate option to fill in blank number 3.

Ans
✗ 1. advantage
✓ 2. ingredient
✗ 3. choice
✗ 4. force

Question ID : **264330169218**
Option 1 ID : **264330663661**
Option 2 ID : **264330663662**
Option 3 ID : **264330663660**
Option 4 ID : **264330663659**
Status : **Answered**
Chosen Option : **2**

Comprehension:

In the following passage, some words have been deleted. Read the passage carefully and select the most appropriate option to fill in each blank.

Everyone (1) _____ that paper is made from trees. But when one looks at trees, one cannot imagine that something as soft and (2)_____ as paper is made from a tree that is so hard and strong. Plant materials such as wood are made of fibres known as cellulose. Cellulose is the primary (3) _____ in papermaking. Raw wood is first (4) _____ into pulp, which consists of a mixture of cellulose, lignin, water and some chemicals. The pulp can be made mechanically through grinders or through chemical processes. The paper (5) _____ in this way is weak and is used to make newspapers, magazines and phonebooks.

SubQuestion No : 84

Q.84 Select the most appropriate option to fill in blank number 4.

Ans
✗ 1. implied
✗ 2. invested
✓ 3. converted
✗ 4. managed

Question ID : **264330169219**
Option 1 ID : **264330663663**
Option 2 ID : **264330663664**
Option 3 ID : **264330663665**
Option 4 ID : **264330663666**
Status : **Answered**
Chosen Option : **1**

Adda247 GET IT ON Google Play

Comprehension:

In the following passage, some words have been deleted. Read the passage carefully and select the most appropriate option to fill in each blank.

Everyone (1) _____ that paper is made from trees. But when one looks at trees, one cannot imagine that something as soft and (2)_____ as paper is made from a tree that is so hard and strong. Plant materials such as wood are made of fibres known as cellulose. Cellulose is the primary (3) _____ in papermaking. Raw wood is first (4) _____ into pulp, which consists of a mixture of cellulose, lignin, water and some chemicals. The pulp can be made mechanically through grinders or through chemical processes. The paper (5) _____ in this way is weak and is used to make newspapers, magazines and phonebooks.

SubQuestion No : 85

Q.85 Select the most appropriate option to fill in blank number 5.

Ans

✗ 1. involved

✓ 2. produced

✗ 3. considered

✗ 4. emphasised

Question ID : **264330169220**
Option 1 ID : **264330663670**
Option 2 ID : **264330663667**
Option 3 ID : **264330663669**
Option 4 ID : **264330663668**
Status : **Answered**
Chosen Option : **3**

Adda247

Adda247 GET IT ON Google Play

Comprehension:

Read the given passage and answer the questions that follow.
The Constituent Assembly of India was a body that was set up to draft and enact a new Constitution for India, which became the supreme law of the country upon its adoption in 1950. The assembly was constituted in 1946, after India's independence from British rule was assured. It was composed of 389 members, including 296 representatives from British India and 93 from the princely states. The assembly held its first session on 9 December 1946 and continued to work for nearly 3 years to complete the drafting of the Constitution. The final document was adopted on 26 November 1949 and came into effect on 26 January 1950, marking the beginning of India's status as a republic.
One of the key features of the Constituent Assembly was its inclusivity. The members of the assembly were drawn from diverse backgrounds and political persuasions, representing a broad spectrum of Indian society. They included representatives from different castes, religions and regions, as well as members with varying levels of education and political experience. This diversity was reflected in the debates and discussions that took place within the assembly, which were often passionate and contentious, but ultimately led to a constitution that was widely regarded as fair and balanced.
The drafting of the Constitution was a complex and lengthy process that required extensive debate and negotiation. The members of the assembly were divided into several committees that were responsible for different aspects of the Constitution, such as the Fundamental Rights Committee, the Union Powers Committee and the Drafting Committee. The most important of these committees was the Drafting Committee, which was headed by Dr. BR Ambedkar, a prominent leader and jurist who played a key role in shaping the final document.
The Constitution that emerged from the Constituent Assembly was a historic document that set the framework for India's democracy and governance. It established India as a sovereign, socialist, secular and democratic republic and outlined a system of government that was based on the principles of separation of powers, federalism and fundamental rights. The Constitution also enshrined a number of progressive provisions that reflected the aspirations of the Indian people, such as the right to equality, the right to freedom of speech and expression and the right to education.
The enforcement of the Constitution on 26 January 1950 was a momentous occasion in Indian history, marking the culmination of a long and hard-fought struggle for independence and self-rule. The day is celebrated every year as Republic Day, a national holiday that is marked by parades, speeches and cultural events across the country. The Constitution remains the cornerstone of India's democracy and is widely regarded as one of the most important and progressive documents of its kind in the world.
Overall, the Constituent Assembly of India was a remarkable achievement, reflecting the spirit of cooperation and compromise that characterised India's struggle for independence. Its legacy continues to shape India's political and social landscape to this day, and its example serves as an inspiration for other countries that seek to establish democratic and inclusive systems of governance.

SubQuestion No : 86

Q.86 Which of the following provisions reflects the aspiration of Indian people in the constitution?

Ans
✗ 1. Sovereign and socialist country
✗ 2. Fundamental rights
✓ 3. Right to equality
✗ 4. Separation of powers

Question ID : **264330168493**
Option 1 ID : **264330660810**
Option 2 ID : **264330660808**
Option 3 ID : **264330660807**
Option 4 ID : **264330660809**
Status : **Answered**
Chosen Option : **3**

Adda247 GET IT ON Google Play

Comprehension:

Read the given passage and answer the questions that follow.
The Constituent Assembly of India was a body that was set up to draft and enact a new Constitution for India, which became the supreme law of the country upon its adoption in 1950. The assembly was constituted in 1946, after India's independence from British rule was assured. It was composed of 389 members, including 296 representatives from British India and 93 from the princely states. The assembly held its first session on 9 December 1946 and continued to work for nearly 3 years to complete the drafting of the Constitution. The final document was adopted on 26 November 1949 and came into effect on 26 January 1950, marking the beginning of India's status as a republic.
One of the key features of the Constituent Assembly was its inclusivity. The members of the assembly were drawn from diverse backgrounds and political persuasions, representing a broad spectrum of Indian society. They included representatives from different castes, religions and regions, as well as members with varying levels of education and political experience. This diversity was reflected in the debates and discussions that took place within the assembly, which were often passionate and contentious, but ultimately led to a constitution that was widely regarded as fair and balanced.
The drafting of the Constitution was a complex and lengthy process that required extensive debate and negotiation. The members of the assembly were divided into several committees that were responsible for different aspects of the Constitution, such as the Fundamental Rights Committee, the Union Powers Committee and the Drafting Committee. The most important of these committees was the Drafting Committee, which was headed by Dr. BR Ambedkar, a prominent leader and jurist who played a key role in shaping the final document.
The Constitution that emerged from the Constituent Assembly was a historic document that set the framework for India's democracy and governance. It established India as a sovereign, socialist, secular and democratic republic and outlined a system of government that was based on the principles of separation of powers, federalism and fundamental rights. The Constitution also enshrined a number of progressive provisions that reflected the aspirations of the Indian people, such as the right to equality, the right to freedom of speech and expression and the right to education.
The enforcement of the Constitution on 26 January 1950 was a momentous occasion in Indian history, marking the culmination of a long and hard-fought struggle for independence and self-rule. The day is celebrated every year as Republic Day, a national holiday that is marked by parades, speeches and cultural events across the country. The Constitution remains the cornerstone of India's democracy and is widely regarded as one of the most important and progressive documents of its kind in the world.
Overall, the Constituent Assembly of India was a remarkable achievement, reflecting the spirit of cooperation and compromise that characterised India's struggle for independence. Its legacy continues to shape India's political and social landscape to this day, and its example serves as an inspiration for other countries that seek to establish democratic and inclusive systems of governance.

SubQuestion No : 87

Q.87 The passage mentions the importance of inclusivity in the Indian Constitution. Which of the following real-world scenarios is the most similar to this theme?

Ans

✗ 1. A restaurant that only serves vegetarian food to cater to people with different dietary needs

✗ 2. A museum that displays art from various themes to promote diversity and understanding

✗ 3. A sports team that only recruits players from a specific region to create a sense of community and shared identity

✓ 4. A company that hires employees of different ages, genders and backgrounds to create a more diverse workforce

Question ID : **264330168495**
Option 1 ID : **264330660815**
Option 2 ID : **264330660816**
Option 3 ID : **264330660818**
Option 4 ID : **264330660817**
Status : **Answered**
Chosen Option : **4**

Adda247 GET IT ON Google Play

Comprehension:

Read the given passage and answer the questions that follow.
The Constituent Assembly of India was a body that was set up to draft and enact a new Constitution for India, which became the supreme law of the country upon its adoption in 1950. The assembly was constituted in 1946, after India's independence from British rule was assured. It was composed of 389 members, including 296 representatives from British India and 93 from the princely states. The assembly held its first session on 9 December 1946 and continued to work for nearly 3 years to complete the drafting of the Constitution. The final document was adopted on 26 November 1949 and came into effect on 26 January 1950, marking the beginning of India's status as a republic.
One of the key features of the Constituent Assembly was its inclusivity. The members of the assembly were drawn from diverse backgrounds and political persuasions, representing a broad spectrum of Indian society. They included representatives from different castes, religions and regions, as well as members with varying levels of education and political experience. This diversity was reflected in the debates and discussions that took place within the assembly, which were often passionate and contentious, but ultimately led to a constitution that was widely regarded as fair and balanced.
The drafting of the Constitution was a complex and lengthy process that required extensive debate and negotiation. The members of the assembly were divided into several committees that were responsible for different aspects of the Constitution, such as the Fundamental Rights Committee, the Union Powers Committee and the Drafting Committee. The most important of these committees was the Drafting Committee, which was headed by Dr. BR Ambedkar, a prominent leader and jurist who played a key role in shaping the final document.
The Constitution that emerged from the Constituent Assembly was a historic document that set the framework for India's democracy and governance. It established India as a sovereign, socialist, secular and democratic republic and outlined a system of government that was based on the principles of separation of powers, federalism and fundamental rights. The Constitution also enshrined a number of progressive provisions that reflected the aspirations of the Indian people, such as the right to equality, the right to freedom of speech and expression and the right to education.
The enforcement of the Constitution on 26 January 1950 was a momentous occasion in Indian history, marking the culmination of a long and hard-fought struggle for independence and self-rule. The day is celebrated every year as Republic Day, a national holiday that is marked by parades, speeches and cultural events across the country. The Constitution remains the cornerstone of India's democracy and is widely regarded as one of the most important and progressive documents of its kind in the world.
Overall, the Constituent Assembly of India was a remarkable achievement, reflecting the spirit of cooperation and compromise that characterised India's struggle for independence. Its legacy continues to shape India's political and social landscape to this day, and its example serves as an inspiration for other countries that seek to establish democratic and inclusive systems of governance.

SubQuestion No : 88

Q.88 Which of the following would be the most appropriate title for the given passage?

Ans
✔ 1. The Formation of Indian Constitution
✘ 2. India's Struggle for Independence
✘ 3. The History of Indian National Congress
✘ 4. The Role of Jawaharlal Nehru in Indian Politics

Question ID : **264330168491**
Option 1 ID : **264330660799**
Option 2 ID : **264330660801**
Option 3 ID : **264330660800**
Option 4 ID : **264330660802**
Status : **Answered**
Chosen Option : **1**

Adda247 GET IT ON Google Play

Comprehension:

Read the given passage and answer the questions that follow.
The Constituent Assembly of India was a body that was set up to draft and enact a new Constitution for India, which became the supreme law of the country upon its adoption in 1950. The assembly was constituted in 1946, after India's independence from British rule was assured. It was composed of 389 members, including 296 representatives from British India and 93 from the princely states. The assembly held its first session on 9 December 1946 and continued to work for nearly 3 years to complete the drafting of the Constitution. The final document was adopted on 26 November 1949 and came into effect on 26 January 1950, marking the beginning of India's status as a republic.
One of the key features of the Constituent Assembly was its inclusivity. The members of the assembly were drawn from diverse backgrounds and political persuasions, representing a broad spectrum of Indian society. They included representatives from different castes, religions and regions, as well as members with varying levels of education and political experience. This diversity was reflected in the debates and discussions that took place within the assembly, which were often passionate and contentious, but ultimately led to a constitution that was widely regarded as fair and balanced.
The drafting of the Constitution was a complex and lengthy process that required extensive debate and negotiation. The members of the assembly were divided into several committees that were responsible for different aspects of the Constitution, such as the Fundamental Rights Committee, the Union Powers Committee and the Drafting Committee. The most important of these committees was the Drafting Committee, which was headed by Dr. BR Ambedkar, a prominent leader and jurist who played a key role in shaping the final document.
The Constitution that emerged from the Constituent Assembly was a historic document that set the framework for India's democracy and governance. It established India as a sovereign, socialist, secular and democratic republic and outlined a system of government that was based on the principles of separation of powers, federalism and fundamental rights. The Constitution also enshrined a number of progressive provisions that reflected the aspirations of the Indian people, such as the right to equality, the right to freedom of speech and expression and the right to education.
The enforcement of the Constitution on 26 January 1950 was a momentous occasion in Indian history, marking the culmination of a long and hard-fought struggle for independence and self-rule. The day is celebrated every year as Republic Day, a national holiday that is marked by parades, speeches and cultural events across the country. The Constitution remains the cornerstone of India's democracy and is widely regarded as one of the most important and progressive documents of its kind in the world.
Overall, the Constituent Assembly of India was a remarkable achievement, reflecting the spirit of cooperation and compromise that characterised India's struggle for independence. Its legacy continues to shape India's political and social landscape to this day, and its example serves as an inspiration for other countries that seek to establish democratic and inclusive systems of governance.

SubQuestion No : 89

Q.89 When was the Constitution of India adopted?

Ans
✗ 1. 9 December 1946
✗ 2. 26 January 1950
✗ 3. 26 January 1946
✓ 4. 26 November 1949

Question ID : **264330168492**
Option 1 ID : **264330660805**
Option 2 ID : **264330660804**
Option 3 ID : **264330660803**
Option 4 ID : **264330660806**
Status : **Answered**
Chosen Option : **4**

Adda247 GET IT ON Google Play

Comprehension:

Read the given passage and answer the questions that follow.
The Constituent Assembly of India was a body that was set up to draft and enact a new Constitution for India, which became the supreme law of the country upon its adoption in 1950. The assembly was constituted in 1946, after India's independence from British rule was assured. It was composed of 389 members, including 296 representatives from British India and 93 from the princely states. The assembly held its first session on 9 December 1946 and continued to work for nearly 3 years to complete the drafting of the Constitution. The final document was adopted on 26 November 1949 and came into effect on 26 January 1950, marking the beginning of India's status as a republic.
One of the key features of the Constituent Assembly was its inclusivity. The members of the assembly were drawn from diverse backgrounds and political persuasions, representing a broad spectrum of Indian society. They included representatives from different castes, religions and regions, as well as members with varying levels of education and political experience. This diversity was reflected in the debates and discussions that took place within the assembly, which were often passionate and contentious, but ultimately led to a constitution that was widely regarded as fair and balanced.
The drafting of the Constitution was a complex and lengthy process that required extensive debate and negotiation. The members of the assembly were divided into several committees that were responsible for different aspects of the Constitution, such as the Fundamental Rights Committee, the Union Powers Committee and the Drafting Committee. The most important of these committees was the Drafting Committee, which was headed by Dr. BR Ambedkar, a prominent leader and jurist who played a key role in shaping the final document.
The Constitution that emerged from the Constituent Assembly was a historic document that set the framework for India's democracy and governance. It established India as a sovereign, socialist, secular and democratic republic and outlined a system of government that was based on the principles of separation of powers, federalism and fundamental rights. The Constitution also enshrined a number of progressive provisions that reflected the aspirations of the Indian people, such as the right to equality, the right to freedom of speech and expression and the right to education.
The enforcement of the Constitution on 26 January 1950 was a momentous occasion in Indian history, marking the culmination of a long and hard-fought struggle for independence and self-rule. The day is celebrated every year as Republic Day, a national holiday that is marked by parades, speeches and cultural events across the country. The Constitution remains the cornerstone of India's democracy and is widely regarded as one of the most important and progressive documents of its kind in the world.
Overall, the Constituent Assembly of India was a remarkable achievement, reflecting the spirit of cooperation and compromise that characterised India's struggle for independence. Its legacy continues to shape India's political and social landscape to this day, and its example serves as an inspiration for other countries that seek to establish democratic and inclusive systems of governance.

SubQuestion No : 90

Q.90 Find the ANTONYM of the word 'combative' from the passage.

Ans
✗ 1. Secular
✗ 2. Legacy
✗ 3. Contentious
✓ 4. Agreeable

Question ID : **264330168494**
Option 1 ID : **264330660813**
Option 2 ID : **264330660814**
Option 3 ID : **264330660811**
Option 4 ID : **264330660812**
Status : **Answered**
Chosen Option : **1**

Adda247 GET IT ON Google Play

Comprehension:

Read the given passage and answer the questions that follow.
Parents and educators frequently criticise today's youth for their irresponsibility. On the other hand, restrictions are met with resistance from teenagers. Despite parents' concerns that teenagers will abuse their freedom, we are dissatisfied that we are required to adhere to so many regulations. We sincerely hope that teachers and parents will begin to trust our judgment more. As teenagers, we shouldn't be shielded from the harsh realities of the world. In our day and mature, such countless individuals are left to fight for themselves. We are fortunate to live in a safe environment, but we ought to also be free to comprehend the adult world and its requirements of us.
It's important for adults to understand that having fun isn't always a bad thing. The outcome will undoubtedly benefit us in the long run by exposing us to the wider world, but it will not result in a night out with friends watching a movie or a day spent reading rather than studying. It would be beneficial for young people to learn about their limits and how much something is beneficial to us.
We also begin to develop our own perspective on the world around us during adolescence. We open up to friends and younger people more. Adults ought to encourage us to keep these close friendships rather than worrying about how far apart we are from them.
If parents want their teenagers to better understand what freedom entails, they might want to think about letting them work part-time, which is common practice in many countries. This would be preferable to limiting them to a monthly allowance. Working teaches us responsibility for our spending and saving, which is an important life skill. We would be more helpful if we were given the responsibility of managing our own finances, especially when it comes to things like getting the most recent comics or eating pizza with friends. It would be preferable to correct us for occasional extravagant behavior because we may make mistakes. However, we all make errors. Everyone makes errors. We ought to be given the opportunity to learn from our mistakes and accept responsibility for them rather than being held accountable for them.
However, it is essential to emphasise that there should be checks and balances in Freedom. Additionally, unrestricted freedom can result in serious consequences. Who hasn't heard of promising young people running away from their studies? In the same way, we should remember that granting someone freedom does not mean removing the safety net that will catch them if they fall. Numerous teenage criminals have slipped through social networks without being observed. In general, it might be preferable to restrict teenagers' freedom so that they can become more responsible adults in adulthood.

SubQuestion No : 91

Q.91 Select the most appropriate synonym of the word 'comprehend'.

Ans
✗ 1. Imply
✗ 2. Appreciate
✓ 3. Grasp
✗ 4. Judge

Question ID : **264330169140**
Option 1 ID : **264330663361**
Option 2 ID : **264330663362**
Option 3 ID : **264330663359**
Option 4 ID : **264330663360**
Status : **Answered**
Chosen Option : **4**

Adda247 GET IT ON Google Play

Comprehension:

Read the given passage and answer the questions that follow.
Parents and educators frequently criticise today's youth for their irresponsibility. On the other hand, restrictions are met with resistance from teenagers. Despite parents' concerns that teenagers will abuse their freedom, we are dissatisfied that we are required to adhere to so many regulations. We sincerely hope that teachers and parents will begin to trust our judgment more. As teenagers, we shouldn't be shielded from the harsh realities of the world. In our day and mature, such countless individuals are left to fight for themselves. We are fortunate to live in a safe environment, but we ought to also be free to comprehend the adult world and its requirements of us.
It's important for adults to understand that having fun isn't always a bad thing. The outcome will undoubtedly benefit us in the long run by exposing us to the wider world, but it will not result in a night out with friends watching a movie or a day spent reading rather than studying. It would be beneficial for young people to learn about their limits and how much something is beneficial to us.
We also begin to develop our own perspective on the world around us during adolescence. We open up to friends and younger people more. Adults ought to encourage us to keep these close friendships rather than worrying about how far apart we are from them.
If parents want their teenagers to better understand what freedom entails, they might want to think about letting them work part-time, which is common practice in many countries. This would be preferable to limiting them to a monthly allowance. Working teaches us responsibility for our spending and saving, which is an important life skill. We would be more helpful if we were given the responsibility of managing our own finances, especially when it comes to things like getting the most recent comics or eating pizza with friends. It would be preferable to correct us for occasional extravagant behavior because we may make mistakes. However, we all make errors. Everyone makes errors. We ought to be given the opportunity to learn from our mistakes and accept responsibility for them rather than being held accountable for them.
However, it is essential to emphasise that there should be checks and balances in Freedom. Additionally, unrestricted freedom can result in serious consequences. Who hasn't heard of promising young people running away from their studies? In the same way, we should remember that granting someone freedom does not mean removing the safety net that will catch them if they fall. Numerous teenage criminals have slipped through social networks without being observed. In general, it might be preferable to restrict teenagers' freedom so that they can become more responsible adults in adulthood.

SubQuestion No : 92

Q.92 Select the central theme of the passage.

Ans
✔ 1. Understanding liberty
✘ 2. Family relationships
✘ 3. Work job stress
✘ 4. Learning and environment

Question ID : **264330169139**
Option 1 ID : **264330663358**
Option 2 ID : **264330663355**
Option 3 ID : **264330663356**
Option 4 ID : **264330663357**
Status : **Answered**
Chosen Option : **1**

Adda247 GET IT ON Google Play

Comprehension:

Read the given passage and answer the questions that follow.
Parents and educators frequently criticise today's youth for their irresponsibility. On the other hand, restrictions are met with resistance from teenagers. Despite parents' concerns that teenagers will abuse their freedom, we are dissatisfied that we are required to adhere to so many regulations. We sincerely hope that teachers and parents will begin to trust our judgment more. As teenagers, we shouldn't be shielded from the harsh realities of the world. In our day and mature, such countless individuals are left to fight for themselves. We are fortunate to live in a safe environment, but we ought to also be free to comprehend the adult world and its requirements of us.
It's important for adults to understand that having fun isn't always a bad thing. The outcome will undoubtedly benefit us in the long run by exposing us to the wider world, but it will not result in a night out with friends watching a movie or a day spent reading rather than studying. It would be beneficial for young people to learn about their limits and how much something is beneficial to us.
We also begin to develop our own perspective on the world around us during adolescence. We open up to friends and younger people more. Adults ought to encourage us to keep these close friendships rather than worrying about how far apart we are from them.
If parents want their teenagers to better understand what freedom entails, they might want to think about letting them work part-time, which is common practice in many countries. This would be preferable to limiting them to a monthly allowance. Working teaches us responsibility for our spending and saving, which is an important life skill. We would be more helpful if we were given the responsibility of managing our own finances, especially when it comes to things like getting the most recent comics or eating pizza with friends. It would be preferable to correct us for occasional extravagant behavior because we may make mistakes. However, we all make errors. Everyone makes errors. We ought to be given the opportunity to learn from our mistakes and accept responsibility for them rather than being held accountable for them.
However, it is essential to emphasise that there should be checks and balances in Freedom. Additionally, unrestricted freedom can result in serious consequences. Who hasn't heard of promising young people running away from their studies? In the same way, we should remember that granting someone freedom does not mean removing the safety net that will catch them if they fall. Numerous teenage criminals have slipped through social networks without being observed. In general, it might be preferable to restrict teenagers' freedom so that they can become more responsible adults in adulthood.

SubQuestion No : 93

Q.93 Based on your reading of the passage, select the correct statement.

Ans
✔ 1. Young people are more receptive to friends.
✘ 2. No obstacles in freedom will make responsible adults.
✘ 3. There should be no checks and balances in adolescence.
✘ 4. Learning environment should be challenging for the youth.

Question ID : **264330169141**
Option 1 ID : **264330663365**
Option 2 ID : **264330663363**
Option 3 ID : **264330663366**
Option 4 ID : **264330663364**
Status : **Answered**
Chosen Option : **1**

Adda247 GET IT ON Google Play

Comprehension:

Read the given passage and answer the questions that follow.
Parents and educators frequently criticise today's youth for their irresponsibility. On the other hand, restrictions are met with resistance from teenagers. Despite parents' concerns that teenagers will abuse their freedom, we are dissatisfied that we are required to adhere to so many regulations. We sincerely hope that teachers and parents will begin to trust our judgment more. As teenagers, we shouldn't be shielded from the harsh realities of the world. In our day and mature, such countless individuals are left to fight for themselves. We are fortunate to live in a safe environment, but we ought to also be free to comprehend the adult world and its requirements of us.
It's important for adults to understand that having fun isn't always a bad thing. The outcome will undoubtedly benefit us in the long run by exposing us to the wider world, but it will not result in a night out with friends watching a movie or a day spent reading rather than studying. It would be beneficial for young people to learn about their limits and how much something is beneficial to us.
We also begin to develop our own perspective on the world around us during adolescence. We open up to friends and younger people more. Adults ought to encourage us to keep these close friendships rather than worrying about how far apart we are from them.
If parents want their teenagers to better understand what freedom entails, they might want to think about letting them work part-time, which is common practice in many countries. This would be preferable to limiting them to a monthly allowance. Working teaches us responsibility for our spending and saving, which is an important life skill. We would be more helpful if we were given the responsibility of managing our own finances, especially when it comes to things like getting the most recent comics or eating pizza with friends. It would be preferable to correct us for occasional extravagant behavior because we may make mistakes. However, we all make errors. Everyone makes errors. We ought to be given the opportunity to learn from our mistakes and accept responsibility for them rather than being held accountable for them.
However, it is essential to emphasise that there should be checks and balances in Freedom. Additionally, unrestricted freedom can result in serious consequences. Who hasn't heard of promising young people running away from their studies? In the same way, we should remember that granting someone freedom does not mean removing the safety net that will catch them if they fall. Numerous teenage criminals have slipped through social networks without being observed. In general, it might be preferable to restrict teenagers' freedom so that they can become more responsible adults in adulthood.

SubQuestion No : 94

Q.94 Select the most appropriate title for the passage.

Ans
✗ 1. Parents and Adults
✓ 2. More Freedom For Greater Responsibility
✗ 3. Youth and Learning
✗ 4. Teenage Problems

Question ID : **264330169137**
Option 1 ID : **264330663347**
Option 2 ID : **264330663349**
Option 3 ID : **264330663350**
Option 4 ID : **264330663348**
Status : **Answered**
Chosen Option : **1**

Adda247 GET IT ON Google Play

Comprehension:

Read the given passage and answer the questions that follow.
Parents and educators frequently criticise today's youth for their irresponsibility. On the other hand, restrictions are met with resistance from teenagers. Despite parents' concerns that teenagers will abuse their freedom, we are dissatisfied that we are required to adhere to so many regulations. We sincerely hope that teachers and parents will begin to trust our judgment more. As teenagers, we shouldn't be shielded from the harsh realities of the world. In our day and mature, such countless individuals are left to fight for themselves. We are fortunate to live in a safe environment, but we ought to also be free to comprehend the adult world and its requirements of us.
It's important for adults to understand that having fun isn't always a bad thing. The outcome will undoubtedly benefit us in the long run by exposing us to the wider world, but it will not result in a night out with friends watching a movie or a day spent reading rather than studying. It would be beneficial for young people to learn about their limits and how much something is beneficial to us.
We also begin to develop our own perspective on the world around us during adolescence. We open up to friends and younger people more. Adults ought to encourage us to keep these close friendships rather than worrying about how far apart we are from them.
If parents want their teenagers to better understand what freedom entails, they might want to think about letting them work part-time, which is common practice in many countries. This would be preferable to limiting them to a monthly allowance. Working teaches us responsibility for our spending and saving, which is an important life skill. We would be more helpful if we were given the responsibility of managing our own finances, especially when it comes to things like getting the most recent comics or eating pizza with friends. It would be preferable to correct us for occasional extravagant behavior because we may make mistakes. However, we all make errors. Everyone makes errors. We ought to be given the opportunity to learn from our mistakes and accept responsibility for them rather than being held accountable for them.
However, it is essential to emphasise that there should be checks and balances in Freedom. Additionally, unrestricted freedom can result in serious consequences. Who hasn't heard of promising young people running away from their studies? In the same way, we should remember that granting someone freedom does not mean removing the safety net that will catch them if they fall. Numerous teenage criminals have slipped through social networks without being observed. In general, it might be preferable to restrict teenagers' freedom so that they can become more responsible adults in adulthood.

SubQuestion No : 95

Q.95 Identify the tone of the passage.

Ans
✗ 1. Fictional
✓ 2. Critical
✗ 3. Descriptive
✗ 4. Comical

Question ID : **264330169138**
Option 1 ID : **264330663354**
Option 2 ID : **264330663351**
Option 3 ID : **264330663352**
Option 4 ID : **264330663353**
Status : **Answered**
Chosen Option : **3**

Adda247 GET IT ON Google Play

Comprehension:

Read the given passage and answer the questions that follow.

Endangered species are those that are at risk of becoming extinct due to various factors such as habitat destruction, poaching, pollution and climate change. The loss of biodiversity and the extinction of species are major environmental concerns, as they can have a ripple effect on the entire ecosystem. Endangered species are important to protect as they play vital roles in maintaining the balance of the ecosystem and contribute to the health and well-being of the planet and its inhabitants.

The importance of conserving endangered species is multifaceted. First and foremost, the loss of biodiversity can have a profound impact on the environment. Every species has a unique role to play in the ecosystem, and their disappearance can trigger a domino effect that can ultimately lead to ecosystem collapse. For example, pollinators such as bees and butterflies play a critical role in maintaining the health and productivity of plant communities. Without them, many plants would not be able to reproduce, and the animals that rely on those plants for food and habitat would also suffer. Similarly, predators such as wolves and lions help to regulate prey populations and prevent overgrazing, which can have negative impacts on the environment.

Endangered species also have cultural and economic value. Many indigenous cultures have close relationships with endangered species and consider them to be an integral part of their heritage and identity. For example, the Maasai people of Kenya have a strong cultural connection to elephants and consider them to be sacred animals. In addition, endangered species can be important sources of income for local communities through ecotourism. For example, the mountain gorillas of Rwanda and Uganda are a major draw for tourists, generating significant revenue for local economies.

Furthermore, endangered species can also have scientific and medical value. Many species contain unique genetic material that can be used to develop new medicines and treatments for a variety of diseases. For example, the rosy periwinkle, a plant species found only in Madagascar, produces two drugs that are used to treat certain types of cancer. In addition, endangered species can serve as indicators of environmental health. Changes in the populations of certain species can indicate changes in the quality of the environment, alerting scientists to potential issues that may require attention.

Conservation efforts are essential to protecting endangered species and preserving biodiversity. These efforts can take many forms, such as habitat restoration, anti-poaching measures and captive breeding programmes. Habitat restoration involves identifying and protecting critical habitats for endangered species and restoring degraded areas to their natural state. Anti-poaching measures are necessary to prevent the illegal hunting and trafficking of endangered species. Captive breeding programmes are used to breed and raise endangered species in captivity with the goal of releasing them into the wild. While these efforts can be costly and time-consuming, they are necessary to ensure the survival of endangered species.

Another key aspect of conservation is education and awareness-raising. Many people are unaware of the threats facing endangered species and the importance of biodiversity. Educating the public and raising awareness can help to promote greater appreciation for the natural world and inspire action to protect it. Additionally, outreach programmes can work with local communities to promote sustainable practices and reduce the impact of human activities on the environment.

In conclusion, the conservation of endangered species is a critical issue that affects the health and well-being of the planet and its inhabitants. Protecting biodiversity is important for maintaining the balance of the ecosystem, preserving cultural and economic value and advancing scientific and medical research. Conservation efforts, including habitat restoration, anti-poaching measures, captive breeding programmes and education and awareness-raising, are necessary to ensure the survival of endangered species and promote a sustainable future.

SubQuestion No : 96

Q.96 Which of the following could be an appropriate title for the given passage?

Ans

✗ 1. The Benefits of Ecotourism for Local Communities

✗ 2. The Impact of Climate Change on the Environment

✓ 3. The Role of Endangered Species in the Ecosystem

✗ 4. The Importance of Biodiversity and its Conservation

Question ID : **264330168455**
Option 1 ID : **264330660670**
Option 2 ID : **264330660669**
Option 3 ID : **264330660668**
Option 4 ID : **264330660667**
Status : **Answered**
Chosen Option : **3**

Adda247 GET IT ON Google Play

Comprehension:

Read the given passage and answer the questions that follow.

Endangered species are those that are at risk of becoming extinct due to various factors such as habitat destruction, poaching, pollution and climate change. The loss of biodiversity and the extinction of species are major environmental concerns, as they can have a ripple effect on the entire ecosystem. Endangered species are important to protect as they play vital roles in maintaining the balance of the ecosystem and contribute to the health and well-being of the planet and its inhabitants.

The importance of conserving endangered species is multifaceted. First and foremost, the loss of biodiversity can have a profound impact on the environment. Every species has a unique role to play in the ecosystem, and their disappearance can trigger a domino effect that can ultimately lead to ecosystem collapse. For example, pollinators such as bees and butterflies play a critical role in maintaining the health and productivity of plant communities. Without them, many plants would not be able to reproduce, and the animals that rely on those plants for food and habitat would also suffer. Similarly, predators such as wolves and lions help to regulate prey populations and prevent overgrazing, which can have negative impacts on the environment.

Endangered species also have cultural and economic value. Many indigenous cultures have close relationships with endangered species and consider them to be an integral part of their heritage and identity. For example, the Maasai people of Kenya have a strong cultural connection to elephants and consider them to be sacred animals. In addition, endangered species can be important sources of income for local communities through ecotourism. For example, the mountain gorillas of Rwanda and Uganda are a major draw for tourists, generating significant revenue for local economies.

Furthermore, endangered species can also have scientific and medical value. Many species contain unique genetic material that can be used to develop new medicines and treatments for a variety of diseases. For example, the rosy periwinkle, a plant species found only in Madagascar, produces two drugs that are used to treat certain types of cancer. In addition, endangered species can serve as indicators of environmental health. Changes in the populations of certain species can indicate changes in the quality of the environment, alerting scientists to potential issues that may require attention.

Conservation efforts are essential to protecting endangered species and preserving biodiversity. These efforts can take many forms, such as habitat restoration, anti-poaching measures and captive breeding programmes. Habitat restoration involves identifying and protecting critical habitats for endangered species and restoring degraded areas to their natural state. Anti-poaching measures are necessary to prevent the illegal hunting and trafficking of endangered species. Captive breeding programmes are used to breed and raise endangered species in captivity with the goal of releasing them into the wild. While these efforts can be costly and time-consuming, they are necessary to ensure the survival of endangered species.

Another key aspect of conservation is education and awareness-raising. Many people are unaware of the threats facing endangered species and the importance of biodiversity. Educating the public and raising awareness can help to promote greater appreciation for the natural world and inspire action to protect it. Additionally, outreach programmes can work with local communities to promote sustainable practices and reduce the impact of human activities on the environment.

In conclusion, the conservation of endangered species is a critical issue that affects the health and well-being of the planet and its inhabitants. Protecting biodiversity is important for maintaining the balance of the ecosystem, preserving cultural and economic value and advancing scientific and medical research. Conservation efforts, including habitat restoration, anti-poaching measures, captive breeding programmes and education and awareness-raising, are necessary to ensure the survival of endangered species and promote a sustainable future.

SubQuestion No : 97

Q.97 Find the ANTONYM of the word 'halt' from the passage.

Ans

✗ 1. Captive

✗ 2. Hides

✓ 3. Trigger

✗ 4. Trafficking

Question ID : **264330168459**
Option 1 ID : **264330660684**
Option 2 ID : **264330660685**
Option 3 ID : **264330660686**
Option 4 ID : **264330660683**
Status : **Answered**
Chosen Option : **3**

Adda247 GET IT ON Google Play

Comprehension:

Read the given passage and answer the questions that follow.
Endangered species are those that are at risk of becoming extinct due to various factors such as habitat destruction, poaching, pollution and climate change. The loss of biodiversity and the extinction of species are major environmental concerns, as they can have a ripple effect on the entire ecosystem. Endangered species are important to protect as they play vital roles in maintaining the balance of the ecosystem and contribute to the health and well-being of the planet and its inhabitants.
The importance of conserving endangered species is multifaceted. First and foremost, the loss of biodiversity can have a profound impact on the environment. Every species has a unique role to play in the ecosystem, and their disappearance can trigger a domino effect that can ultimately lead to ecosystem collapse. For example, pollinators such as bees and butterflies play a critical role in maintaining the health and productivity of plant communities. Without them, many plants would not be able to reproduce, and the animals that rely on those plants for food and habitat would also suffer. Similarly, predators such as wolves and lions help to regulate prey populations and prevent overgrazing, which can have negative impacts on the environment.
Endangered species also have cultural and economic value. Many indigenous cultures have close relationships with endangered species and consider them to be an integral part of their heritage and identity. For example, the Maasai people of Kenya have a strong cultural connection to elephants and consider them to be sacred animals. In addition, endangered species can be important sources of income for local communities through ecotourism. For example, the mountain gorillas of Rwanda and Uganda are a major draw for tourists, generating significant revenue for local economies.
Furthermore, endangered species can also have scientific and medical value. Many species contain unique genetic material that can be used to develop new medicines and treatments for a variety of diseases. For example, the rosy periwinkle, a plant species found only in Madagascar, produces two drugs that are used to treat certain types of cancer. In addition, endangered species can serve as indicators of environmental health. Changes in the populations of certain species can indicate changes in the quality of the environment, alerting scientists to potential issues that may require attention.
Conservation efforts are essential to protecting endangered species and preserving biodiversity. These efforts can take many forms, such as habitat restoration, anti-poaching measures and captive breeding programmes. Habitat restoration involves identifying and protecting critical habitats for endangered species and restoring degraded areas to their natural state. Anti-poaching measures are necessary to prevent the illegal hunting and trafficking of endangered species. Captive breeding programmes are used to breed and raise endangered species in captivity with the goal of releasing them into the wild. While these efforts can be costly and time-consuming, they are necessary to ensure the survival of endangered species.
Another key aspect of conservation is education and awareness-raising. Many people are unaware of the threats facing endangered species and the importance of biodiversity. Educating the public and raising awareness can help to promote greater appreciation for the natural world and inspire action to protect it. Additionally, outreach programmes can work with local communities to promote sustainable practices and reduce the impact of human activities on the environment.
In conclusion, the conservation of endangered species is a critical issue that affects the health and well-being of the planet and its inhabitants. Protecting biodiversity is important for maintaining the balance of the ecosystem, preserving cultural and economic value and advancing scientific and medical research. Conservation efforts, including habitat restoration, anti-poaching measures, captive breeding programmes and education and awareness-raising, are necessary to ensure the survival of endangered species and promote a sustainable future.

SubQuestion No : 98

Q.98 Which of the following is an example of a real-world connection to the concept of indigenous culture, as discussed in the passage?

Ans
✗ 1. The role of endangered species in maintaining the balance of the ecosystem
✗ 2. The economic benefits of ecotourism in areas with endangered species
✗ 3. The use of genetic material from endangered species to develop new medicines
✓ 4. The importance of preserving the cultural identity of endangered species

Question ID : **264330168456**
Option 1 ID : **264330660674**
Option 2 ID : **264330660672**
Option 3 ID : **264330660673**
Option 4 ID : **264330660671**
Status : **Answered**
Chosen Option : **1**

Adda247 GET IT ON Google Play

Comprehension:

Read the given passage and answer the questions that follow.
Endangered species are those that are at risk of becoming extinct due to various factors such as habitat destruction, poaching, pollution and climate change. The loss of biodiversity and the extinction of species are major environmental concerns, as they can have a ripple effect on the entire ecosystem. Endangered species are important to protect as they play vital roles in maintaining the balance of the ecosystem and contribute to the health and well-being of the planet and its inhabitants.
The importance of conserving endangered species is multifaceted. First and foremost, the loss of biodiversity can have a profound impact on the environment. Every species has a unique role to play in the ecosystem, and their disappearance can trigger a domino effect that can ultimately lead to ecosystem collapse. For example, pollinators such as bees and butterflies play a critical role in maintaining the health and productivity of plant communities. Without them, many plants would not be able to reproduce, and the animals that rely on those plants for food and habitat would also suffer. Similarly, predators such as wolves and lions help to regulate prey populations and prevent overgrazing, which can have negative impacts on the environment.
Endangered species also have cultural and economic value. Many indigenous cultures have close relationships with endangered species and consider them to be an integral part of their heritage and identity. For example, the Maasai people of Kenya have a strong cultural connection to elephants and consider them to be sacred animals. In addition, endangered species can be important sources of income for local communities through ecotourism. For example, the mountain gorillas of Rwanda and Uganda are a major draw for tourists, generating significant revenue for local economies.
Furthermore, endangered species can also have scientific and medical value. Many species contain unique genetic material that can be used to develop new medicines and treatments for a variety of diseases. For example, the rosy periwinkle, a plant species found only in Madagascar, produces two drugs that are used to treat certain types of cancer. In addition, endangered species can serve as indicators of environmental health. Changes in the populations of certain species can indicate changes in the quality of the environment, alerting scientists to potential issues that may require attention.
Conservation efforts are essential to protecting endangered species and preserving biodiversity. These efforts can take many forms, such as habitat restoration, anti-poaching measures and captive breeding programmes. Habitat restoration involves identifying and protecting critical habitats for endangered species and restoring degraded areas to their natural state. Anti-poaching measures are necessary to prevent the illegal hunting and trafficking of endangered species. Captive breeding programmes are used to breed and raise endangered species in captivity with the goal of releasing them into the wild. While these efforts can be costly and time-consuming, they are necessary to ensure the survival of endangered species.
Another key aspect of conservation is education and awareness-raising. Many people are unaware of the threats facing endangered species and the importance of biodiversity. Educating the public and raising awareness can help to promote greater appreciation for the natural world and inspire action to protect it. Additionally, outreach programmes can work with local communities to promote sustainable practices and reduce the impact of human activities on the environment.
In conclusion, the conservation of endangered species is a critical issue that affects the health and well-being of the planet and its inhabitants. Protecting biodiversity is important for maintaining the balance of the ecosystem, preserving cultural and economic value and advancing scientific and medical research. Conservation efforts, including habitat restoration, anti-poaching measures, captive breeding programmes and education and awareness-raising, are necessary to ensure the survival of endangered species and promote a sustainable future.

SubQuestion No : 99

Q.99 Which of the following statements can be inferred from the passage?

Ans
✔ 1. Conserving endangered species is important for maintaining the balance of the ecosystem and preserving cultural and economic value.
✘ 2. Endangered species have no economic value and should not be conserved.
✘ 3. Captive breeding programmes are the only effective way to protect endangered species.
✘ 4. The loss of biodiversity has no significant impact on the environment.

Question ID : **264330168457**
Option 1 ID : **264330660677**
Option 2 ID : **264330660675**
Option 3 ID : **264330660678**
Option 4 ID : **264330660676**
Status : **Answered**
Chosen Option : **3**

Adda247 GET IT ON Google Play

Comprehension:

Read the given passage and answer the questions that follow.
Endangered species are those that are at risk of becoming extinct due to various factors such as habitat destruction, poaching, pollution and climate change. The loss of biodiversity and the extinction of species are major environmental concerns, as they can have a ripple effect on the entire ecosystem. Endangered species are important to protect as they play vital roles in maintaining the balance of the ecosystem and contribute to the health and well-being of the planet and its inhabitants.
The importance of conserving endangered species is multifaceted. First and foremost, the loss of biodiversity can have a profound impact on the environment. Every species has a unique role to play in the ecosystem, and their disappearance can trigger a domino effect that can ultimately lead to ecosystem collapse. For example, pollinators such as bees and butterflies play a critical role in maintaining the health and productivity of plant communities. Without them, many plants would not be able to reproduce, and the animals that rely on those plants for food and habitat would also suffer. Similarly, predators such as wolves and lions help to regulate prey populations and prevent overgrazing, which can have negative impacts on the environment.
Endangered species also have cultural and economic value. Many indigenous cultures have close relationships with endangered species and consider them to be an integral part of their heritage and identity. For example, the Maasai people of Kenya have a strong cultural connection to elephants and consider them to be sacred animals. In addition, endangered species can be important sources of income for local communities through ecotourism. For example, the mountain gorillas of Rwanda and Uganda are a major draw for tourists, generating significant revenue for local economies.
Furthermore, endangered species can also have scientific and medical value. Many species contain unique genetic material that can be used to develop new medicines and treatments for a variety of diseases. For example, the rosy periwinkle, a plant species found only in Madagascar, produces two drugs that are used to treat certain types of cancer. In addition, endangered species can serve as indicators of environmental health. Changes in the populations of certain species can indicate changes in the quality of the environment, alerting scientists to potential issues that may require attention.
Conservation efforts are essential to protecting endangered species and preserving biodiversity. These efforts can take many forms, such as habitat restoration, anti-poaching measures and captive breeding programmes. Habitat restoration involves identifying and protecting critical habitats for endangered species and restoring degraded areas to their natural state. Anti-poaching measures are necessary to prevent the illegal hunting and trafficking of endangered species. Captive breeding programmes are used to breed and raise endangered species in captivity with the goal of releasing them into the wild. While these efforts can be costly and time-consuming, they are necessary to ensure the survival of endangered species.
Another key aspect of conservation is education and awareness-raising. Many people are unaware of the threats facing endangered species and the importance of biodiversity. Educating the public and raising awareness can help to promote greater appreciation for the natural world and inspire action to protect it. Additionally, outreach programmes can work with local communities to promote sustainable practices and reduce the impact of human activities on the environment.
In conclusion, the conservation of endangered species is a critical issue that affects the health and well-being of the planet and its inhabitants. Protecting biodiversity is important for maintaining the balance of the ecosystem, preserving cultural and economic value and advancing scientific and medical research. Conservation efforts, including habitat restoration, anti-poaching measures, captive breeding programmes and education and awareness-raising, are necessary to ensure the survival of endangered species and promote a sustainable future.

SubQuestion No : 100

Q.100 Which of the following statements best explains how mountain gorillas are contributing to the local economy of Rwanda?

Ans
✔ 1. Mountain gorillas are a major tourist attraction, generating significant revenue through ecotourism.

✘ 2. Rwanda exports mountain gorilla products such as ivory and hides, generating significant revenue.

✘ 3. Mountain gorillas are hunted for their meat and sold to the local markets, generating significant revenue.

✘ 4. Mountain gorillas are kept in captivity and rented out for scientific research, generating significant revenue.

Question ID : **264330168458**
Option 1 ID : **264330660681**
Option 2 ID : **264330660680**
Option 3 ID : **264330660679**
Option 4 ID : **264330660682**
Status : **Answered**
Chosen Option : **1**