Reasoning Mega Quiz for SSC CHSL

Q1. Select the related word/letters/number from the given alternatives.
Rajiv Gandhi Airport : Hyderabad : : Indira Gandhi Airport : ?
(a) Mumbai
(b) Bangalore
(c) Delhi
(d) Kolkata

Q2. Select the related word/letters/number from the given alternatives.
TEW : PAS : : IVX : ?
(a) ETR
(b) SQR
(c) ERT
(d) RNP

Q3. Select the related word/letters/number from the given alternatives.
PEON : QGRR : : RUDE : ?
(a) MLNO
(b) SWGI
(c) TVSA
(d) STRR

Q4. Select the related word/letters/number from the given alternatives.
167 : 43 : : 245 : ?
(a) 75
(b) 22
(c) 72
(d) 91

Q5. Find out the odd word/letters/number/number pair from the given alternatives.
(a) Hazy
(b) Cloudy
(c) Translucent
(d) Transparent

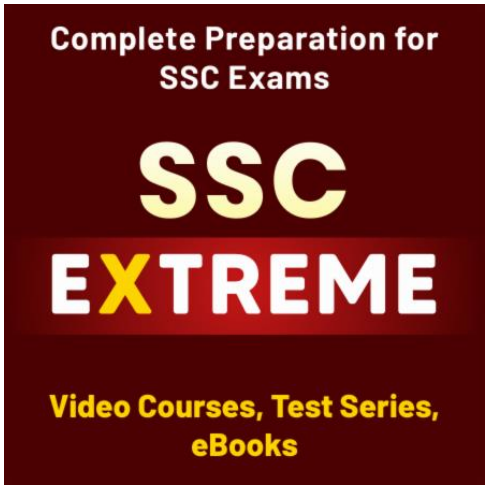

Q6. Find out the odd word/letters/number/number pair from the given alternatives.
(a) IDD
(b) AGG
(c) UTT
(d) REE

Q7. Find out the odd word/letters/number/number pair from the given alternatives.
(a) 286
(b) 374
(c) 143
(d) 279

Q8. Find out the odd word/letters/number/number pair from the given alternatives.
(a) 358
(b) 853
(c) 538
(d) 240

Q9. A series is given with one term missing. Choose the correct alternative from the given ones that will complete the series.
Thousand, Ten thousand, Lakh, Ten lakh, ?
(a) Ones
(b) Hundred
(c) Ten crore
(d) Crore

Q10. A series is given with one term missing. Choose the correct alternative from the given ones that will complete the series.
ABC, BDF, DHL, ?
(a) RST
(b) HPX
(c) CDE
(d) EGF

Q11. Find out the odd word/letters/number/number pair from the given alternatives.
(a) POR
(b) MEF
(c) TUD
(d) STD

Q12. Find out the odd word/letters/number/number pair from the given alternatives.
(a) 636
(b) 749
(c) 864
(d) 989

Q13. Find out the odd word/letters/number/number pair from the given alternatives.
(a) 1728
(b) 2197
(c) 3266
(d) 2744

Q14. A series is given with one term missing. Choose the correct alternative from the given ones that will complete the series.
Jupiter, ? , Uranus, Neptune
(a) Saturn
(b) Earth
(c) Pluto
(d) Mercury

Q15. A series is given with one term missing. Choose the correct alternative from the given ones that will complete the series.
TP, UQ, WS, ZV, ?
(a) EY
(b) DZ
(c) CY
(d) CZ

Q16. A series is given with one term missing. Choose the correct alternative from the given ones that will complete the series.
RP, DM, SQ, CL, TR, ?
(a) AJ
(b) US
(c) DM
(d) BK

Q17. A series is given with one term missing. Choose the correct alternative from the given ones that will complete the series.
-1, 1, 4, 9, 16, ?
(a) 24
(b) 27
(c) 26
(d) 36

Q18.

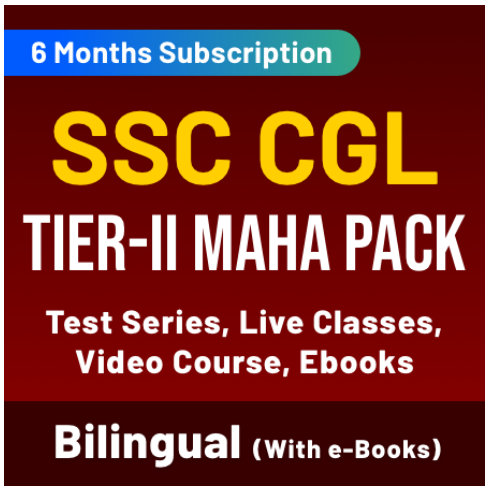

In the following question, two statements are given each followed by two conclusions I and II. You have to consider the statements to be true even if they seem to be at variance from commonly known facts. You have to decide which of the given conclusions, if any, follows from the given statements.
Statements:
(I) Some notes are coins.
(II) No coin is a card.

Conclusion:
(I) All cards can be notes.
(II) Some notes are neither coins nor cards.
(a) Conclusion I follows
(b) Conclusion II follows
(c) Neither I nor II follows
(d) Both I and II follows

Q19. If 27th December 2009 was a Thursday, then what day of the week was it on 1st March 2010?
(a) Thursday
(b) Friday
(c) Sunday
(d) Monday

Q20. Arrange the given words in the sequence in which they occur in the dictionary.
i. Obstacle
ii. Obscure
iii. Obsession
iv. Obstruct
(a) iii, iv, i, ii
(b) i, iv, iii, ii
(c) ii, iii, i, iv
(d) iv, iii, ii, i

Q21. A word is represented by only one set of numbers as given in any one of the alternatives. The sets of numbers given in the alternatives are represented by two classes of alphabets as shown in the given two matrices. The columns and rows of Matrix-I are numbered from 0 to 4 and that of Matrix-II are numbered from 5 to 9. A letter from these matrices can be represented first by its row and next by its column, for example, 'N' can be represented by 23, 77 etc. and 'R' can be represented by 14, 95 etc. Similarly, you have to identify the set for the word 'FIRED'.

Matrix – I

	0	1	2	3	4
0	F	D	P	R	B
1	G	E	R	A	R
2	H	R	O	N	E
3	R	C	T	E	G
4	S	I	E	T	Q

Matrix – II

	5	6	7	8	9
5	S	H	U	H	G
6	D	L	H	F	F
7	E	H	N	I	D
8	Q	S	I	X	A
9	R	I	F	B	S

(a) 00, 78, 12, 00, 01
(b) 97, 87, 95, 75, 65
(c) 68, 66, 14, 24, 01
(d) 67, 41, 55, 11, 31

Q22. Introducing a girl, Poonam says, "She is the daughter of the only sister of the son of my mother". How is that girl related to Poonam?

(a) Cousin

(b) Niece

(c) Sister-in-law

(d) Daughter

Q23. If a mirror is placed on the line MN, then which of the answer figures is the right image of the given figure?

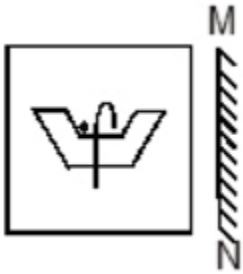

(a)

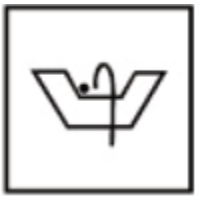

(b)

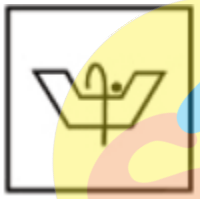

(c)

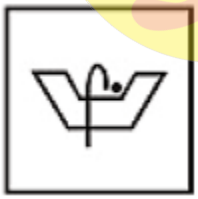

(d)

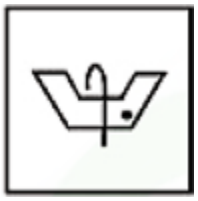

sscadda.com

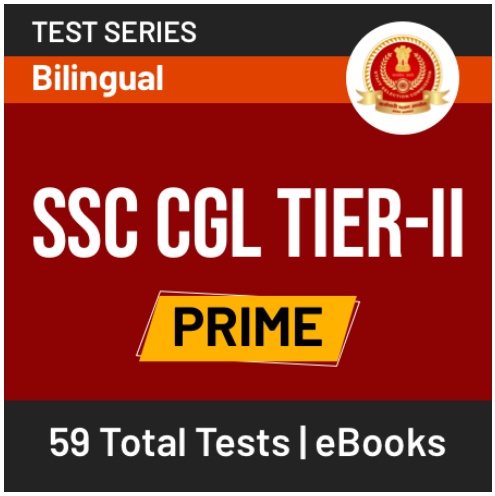

Q24. Identify the diagram that best represents the relationship among the given classes.
Animals, Lion, Tiger

(a)

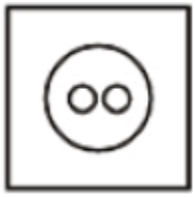

(b)

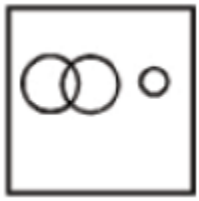

(c)

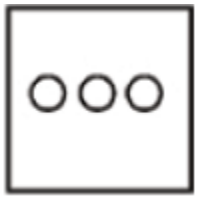

(d)

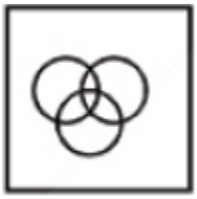

Q25. A piece of paper is folded and punched as shown below in the question figures. From the given answer figures, indicate how it will appear when opened.

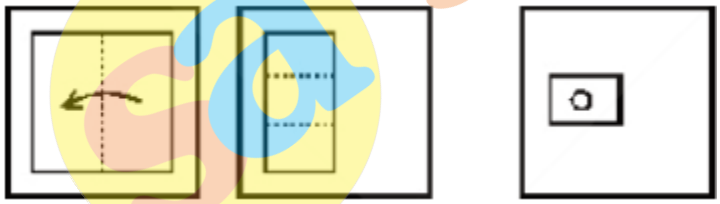

(a)

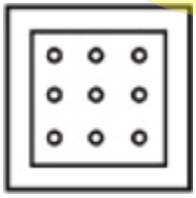

(b)

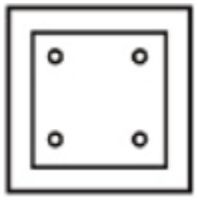

(c)

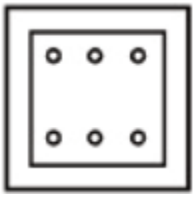

(d)

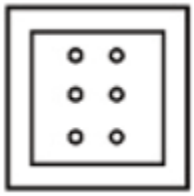

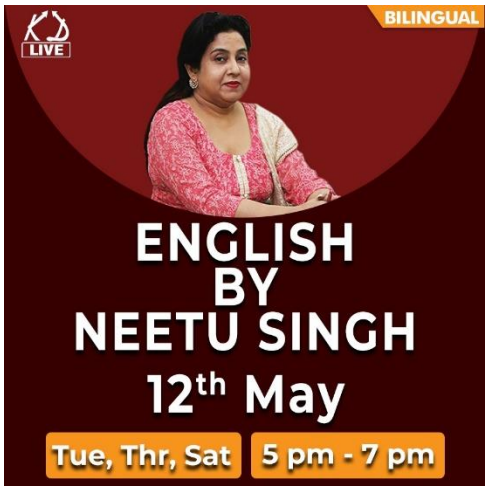

Q26. In a certain code language, 'NIGERIA' is written as '@#^$?#*'. How is 'GINGER' written in that code language?

(a) ^#$@^?
(b) ^#@^$?
(c) ^#@$^?
(d) #$@$^?

Q27. In the following question, select the missing number from the given series.

45	55	26
50	51	65
60	49	?

(a) 19
(b) 43
(c) 64
(d) 23

Q28. If "-" means "plus", "x" means "divide", "÷" means "multiply" and "+" means "minus", then 26 + 400 x 20 – 21 ÷ 12 = ?

(a) 258
(b) 219
(c) 216
(d) 230

Q29. Which set of letters when sequentially placed at the gaps in the given letter series shall complete it?

_BA_BBA_AB_B

(a) ABAB
(b) AAAB
(c) BBAB
(d) BBBA

Q30.

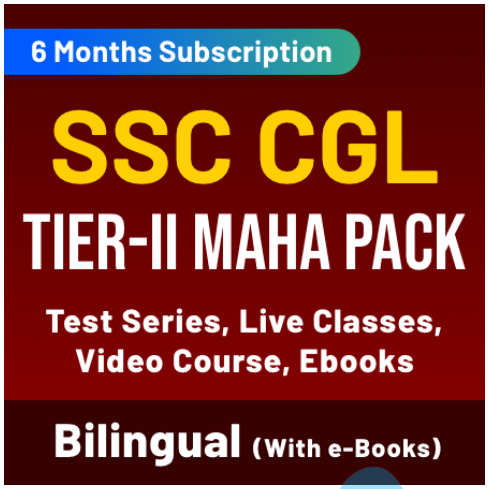

A cat is chasing a mouse. The cat moves towards north for 25m, takes a right turn and move 100m, turns towards the south and moves 25m further. Finally, it turns left and moves 55m. What is the distance between the initial and the final position of the cat?

(a) 185m
(b) 155m
(c) 190m
(d) 135m