Reasoning for SSC CGL

Q1. P is shorter than Q but taller than T. R is the tallest and S is shorter than P but not the shortest. Who is second last in the descending order of height?
(a) P
(b) Q
(c) S
(d) T

Q2. In the following question, select the word which cannot be formed using the letters of the given word.
QUALIFICATION
(a) LIAR
(b) FIAT
(c) LION
(d) FICTION

Q3. In the following question, select the word which cannot be formed using the letters of the given word.
POSSESSION
(a) SESSION
(b) POSE
(c) POISE
(d) OBSESS

Q4. In a certain code language, "RANGE" is written as "FIQEW" and "ARAGE" is written as "FIDVF". How is "PRANK" written in that code language?
(a) MQEWV
(b) LPDVU
(c) UVDPL
(d) VWEQM

Q5. In a certain code language, "HAUNTED" is written as "4013592" and "RINGED" is written as "763892". How is "HINGE" written in that code language?
(a) 36589
(b) 57864
(c) 40359
(d) 46389

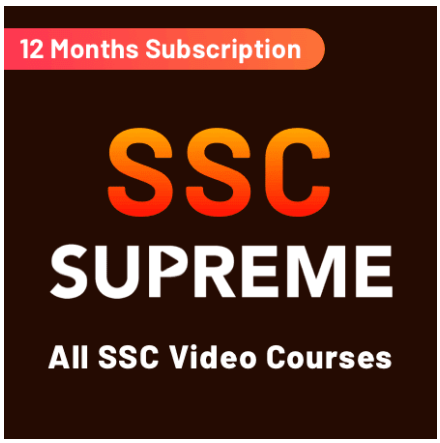

Q6. If "P" denotes "divided by", "R" denotes "added to", "S" denotes "subtracted from" and "Q" denotes "multiplied by", then

48 P 4 R 3 Q 4 S 6 Q 4 = ?

(a) 20

(b) 1

(c) 6

(d) 0

Q7. In the following question, correct the equation by interchanging two numbers.

9 × 3 – 8 ÷ 2 + 7 = 26

(a) 3 and 7

(b) 9 and 2

(c) 7 and 9

(d) 3 and 8

Q8. If 9 θ 11 α 2 = 40 and 13 θ 12 α 3 = 75, then 40 θ 41 α 5 = ?

(a) 340

(b) 365

(c) 320

(d) 405

Q9. If 8 α 48, 12 α 120 and 15 α 195, then what is the value of 'A' in 19 α A?

(a) 323

(b) 347

(c) 360

(d) 312

Q10. In the following question, select the number which can be placed at the sign of question mark (?) from the given alternatives.

7	8	2
2	3	3
4	1	7
5	6	?

(a) 1

(b) 2

(c) 4

(d) 6

Q11. Which answer figure will complete the pattern in the question figure?

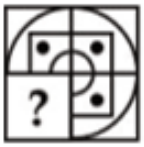

(a)

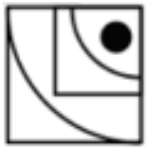

(b)

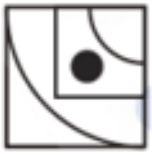

(c)

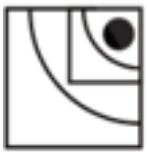

(d)

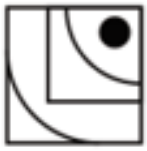

Q12. Which answer figure will complete the pattern in the question figure?

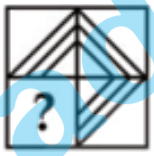

(a)

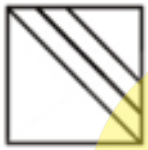

(b)

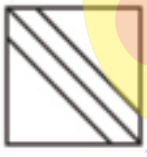

(c)

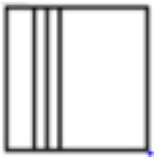

(d)

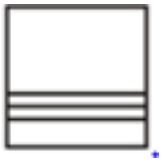

TEST SERIES
Bilingual
SSC
KA SOORMA
CGL & CHSL TIER-I
185+ TOTAL TESTS

Q13. From the given answer figures, select the one in which the question figure is hidden/embedded.

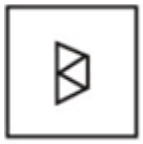

(a)

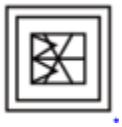

(b)

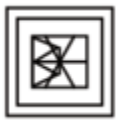

(c)

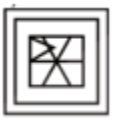

(d)

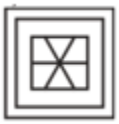

Q14. From the given answer figures, select the one in which the question figure is hidden/embedded.

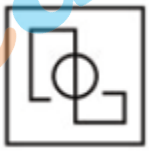

(a)

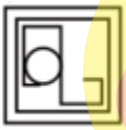

(b)

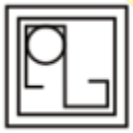

(c)

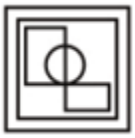

(d)

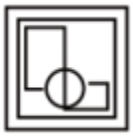

sscadda.com

Q15. A piece of paper is folded and punched as shown below in the question figures. From the given answer figures, indicate how it will appear when opened?

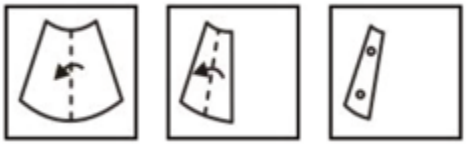

(a)

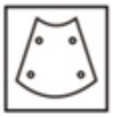

(b)

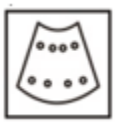

(c)

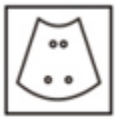

(d)

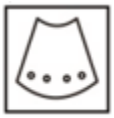

Q16. A piece of paper is folded and punched as shown below in the question figures. From the given answer figures, indicate how it will appear when opened?

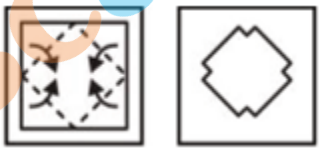

(a)

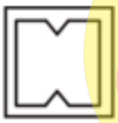

(b)

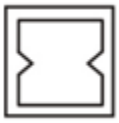

(c)

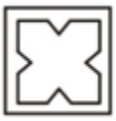

(d)

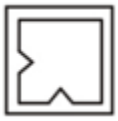

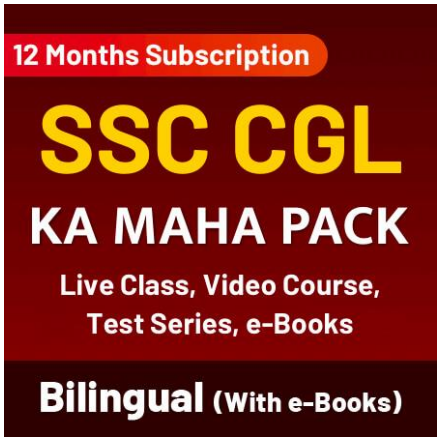

Q17. If a mirror is placed on the line AB, then which of the answer figures is the right image of the given figure?

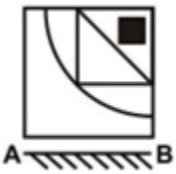

(a)

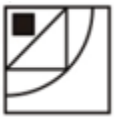

(b)

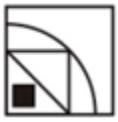

(c)

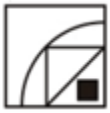

(d)

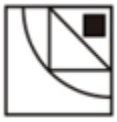

Q18. If a mirror is placed on the line AB, then which of the answer figures is the right image of the given figure?

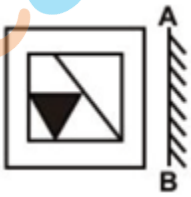

(a)

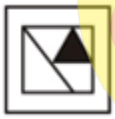

(b)

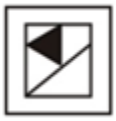

(c)

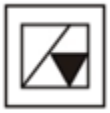

(d)

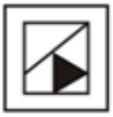

Q19. A word is represented by only one set of numbers as given in any one of the alternatives. The sets of numbers given in the alternatives are represented by two classes of alphabets as shown in the given two matrices. The columns and rows of Matrix-I are numbered from 0 to 4 and that of Matrix-II are numbered from 5 to 9. A letter from these matrices can be represented first by its row and next by its column, for example, 'L' can be represented by 11, 42, etc., and 'A' can be represented by 65, 96, etc. Similarly, you have to identify the set for the word "FISH".

Matrix-I

	0	1	2	3	4
0	P	I	Y	F	L
1	F	L	P	I	Y
2	I	Y	F	L	P
3	L	P	I	Y	F
4	Y	F	L	P	I

Matrix-II

	5	6	7	8	9
5	H	S	E	A	P
6	A	P	H	S	E
7	S	E	A	P	H
8	P	H	S	E	A
9	E	A	P	H	S

(a) 66, 00, 68, 14
(b) 95, 44, 87, 33
(c) 89, 32, 75, 42
(d) 41, 13, 68, 86

Q20. A word is represented by only one set of numbers as given in any one of the alternatives. The sets of numbers given in the alternatives are represented by two classes of alphabets as shown in the given two matrices. The columns and rows of Matrix-I are numbered from 0 to 4 and that of Matrix-II are numbered from 5 to 9. A letter from these matrices can be represented first by its row and next by its column, for example, 'M' can be represented by 22, 44, etc., and 'T' can be represented by 67, 96, etc. Similarly, you have to identify the set for the word "CROPS".

Matrix-I

	0	1	2	3	4
0	M	C	O	S	N
1	C	N	S	M	O
2	N	O	M	C	S
3	S	M	N	O	C
4	O	S	C	N	M

Matrix-II

	5	6	7	8	9
5	T	U	Q	P	R
6	P	R	T	U	Q
7	U	Q	P	R	T
8	Q	P	R	T	U
9	R	T	U	Q	P

(a) 13, 68, 10, 67, 40
(b) 42, 89, 41, 85, 31
(c) 34, 66, 33, 58, 30
(d) 13, 56, 24, 95, 14

Q21. Introducing a man, Ranu said. "He is the only son of my grandmother's only child". How is the man related to Ranu?
(a) Father
(b) Brother
(c) Son
(d) Grand Father

TEST SERIES
Bilingual
SSC
KA SOORMA
CGL TIER-I
140+ TOTAL TESTS

Q22. Direction : There are three statements which are followed by three conclusions. Choose the conclusion which logically follow/follows from the given statements

Statements: Money plays a vital role in politics.

Conclusions:

1. The poor can never become politicians.
2. All the rich men take part in politics.

(a) Only conclusion I follows
(b) Only conclusion II follows
(c) Either I or II follows
(d) Neither I nor II follows

Q23. Pointing to a man in a photograph, Isha said. "His father's only son is my father". How is Isha related to that Man?

(a) Sister
(b) Niece
(c) Mother
(d) Daughter

Q24. If in a certain language, COMPUTER is coded as 24681973. How is ROTER coded in that language?

(a) 3 7 6 8 9
(b) 3 9 4 3 7
(c) 3 4 9 7 3
(d) 3 6 8 3 4

Q25. Insert the missing character depicted by ?'

4	8	5
3	2	3
5	4	5
17	20	?

(a) 15
(b) 20
(c) 42
(d) 12

TEST SERIES
Bilingual
SSC
KA SOORMA
CHSL TIER-I
125+ TOTAL TESTS