Reasoning Mega Quiz for SSC CGL – Advanced Level

Q1. If NO = 210 and AAP = 16, then CAP = ?
(a) 50
(b) 200
(c) 48
(d) 240

Q2. Select the set in which the numbers are related in the same way as are the numbers of the following set. (8, 30, 9)
(a) (8, 24, 16)
(b) (27, 60, 16)
(c) (16, 40, 25)
(d) (27, 50, 25)

Q3. Select the set in which the numbers are related in the same way as are the numbers of the following set. (3, 21, 4)
(a) (2, 16, 3)
(b) (4, 21, 3)
(c) (5, 20, 4)
(d) (2, 16, 4)

Q4. Three of the following four letters cluster are alike in a certain way and one is different. Pick odd one out
(a) CFIL
(b) HIJK
(c) NPRT
(d) QSTV

Q5. Three of the following four numbers are alike In Certain way and one is different. Pick the number that is different from the rest.
(a) 162
(b) 198
(c) 452
(d) 252

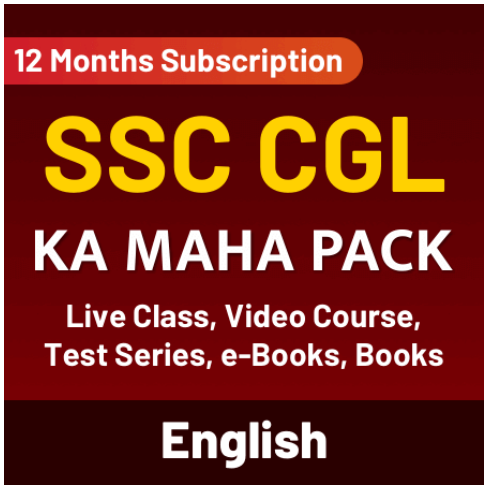

Q6. Arrange the following words in a logical and meaningful order.

1. Cook
2. Buy
3. Dinner
4. Market
5. Vegetable

(a) 4, 3, 2, 1, 5
(b) 4, 2, 5, 1, 3
(c) 4, 5, 2, 1, 3
(d) 4, 2, 1, 5, 3

Q7. Select the venn diagram that best illustration the relationship between the following classes.
Uncle, Relatives, Rich

(a) 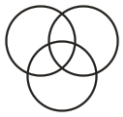

(b) 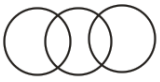

(c) 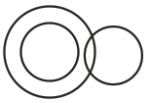

(d) 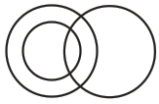

Q8.

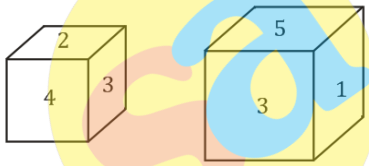

Two different position of the same dice are

Which number will be at top if 1 is at the bottom?

(a) 2
(b) 3
(c) 4
(d) 6

Q9. 'Arbitrator' is related to 'settlement' in the same way as 'Lawyer' is related to '___'?

(a) Justice
(b) Injustice
(c) Communication.
(d) Advocate.

Q10. Three of the following four words are alike in a certain way one is different pick the odd one out.
(a) LN
(b) MN
(c) NP
(d) PR

Q11. Three of the following four words are alike in a certain way one is different pick the odd one out.
(a) 89
(b) 56
(c) 50
(d) 62

Q12. Three of the following four words are alike in a certain way one is different pick the odd one out.
(a) Stream
(b) Rivulet
(c) River
(d) Valley

Q13. Three of the following four words are alike in a certain way one is different pick the odd one out.
(a) Ludo
(b) Polo
(c) Chess
(d) Carrom

Q14. Three of the following four words are alike in a certain way one is different pick the odd one out.
(a) EDC
(b) IHG
(c) KLM
(d) VUT

Direction (15-19): In each of the following questions find out the alternative which will replace the question mark.

Q15. CUP : LIPS :: BIRD
(a) BUSS
(b) GRASS
(c) FOREST
(d) BEAK

Q16. Peacock : India :: Beas : ?
(a) Australia
(b) America
(c) Russia
(d) Canada

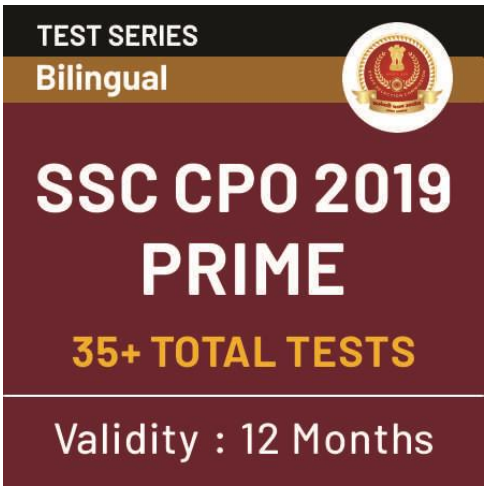

Q17. TEA : VGC :: BUS : ?
(a) CVT
(b) DWT
(c) DWU
(d) CWT

Q18. 143 : 64 :: 153 : ?
(a) 45
(b) 81
(c) 53
(d) 49

Q19. 289 : 17 :: 961 : ?
(a) 29
(b) 31
(c) 27
(d) 19

Q20. Select the combination of letter that when sequentially placed in the gap of the following letter series.
b_cb_c_b_.
(a) bbcb
(b) ccbb
(c) bbbc
(d) cbcb

Q21. Which number will replace the question mark (?) in following series?
3, 7, 10, 17, ? , 44.
(a) 20
(b) 19
(c) 21
(d) 27

Q22. Which number will replace the question mark (?) in the following series?
P2R, S3V, W4A, ……..
(a) B6E
(b) C5G
(c) C5H
(d) D5E

Q23. In a Code language VICTORY is written as CIVUYRO. How will CHENNEL is written as?
(a) CHENLEN
(b) CEHMLEN
(c) CHEOLNE
(d) EHCOLEN

Q24. Select the number pair in which the two number are related. In the same way as are the two number of the following.

24 : 30

(a) 22 : 23
(b) 24 : 28
(c) 48 : 40
(d) 30 : 38

TEST SERIES
Bilingual
SSC CGL 2019-20
PRIME
400+ TOTAL TESTS
Validity : 12 Months

Q25.

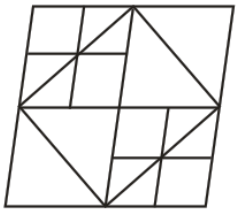

How many triangles in the following fig.

(a) 20
(b) 22
(c) 24
(d) 26

sscadda.com